Mystery Money Grid (Australian Coins)

Can you work out what the missing coins are?

	$ 3.40	$ 2.70	$ 2.05	$ 3.75	$ 2.15	$ 2.50
$ 1.65		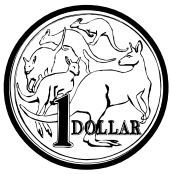	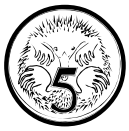		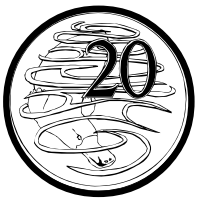	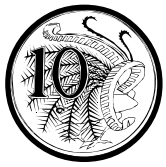
$ 2.45	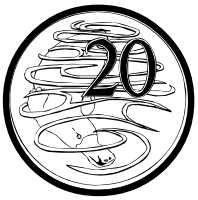	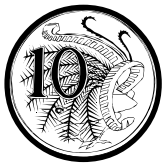		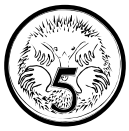		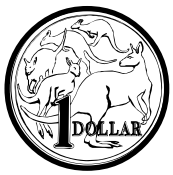
$ 1.80	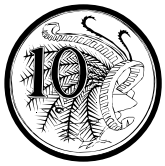	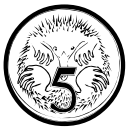	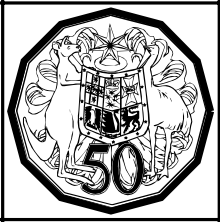	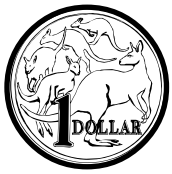		
$ 3.90	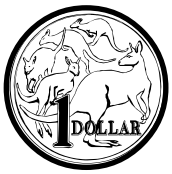	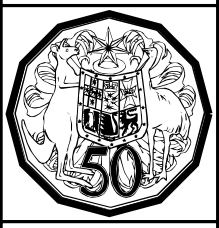		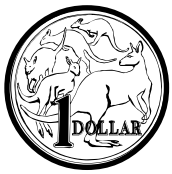		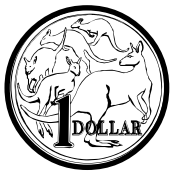
$ 3.00	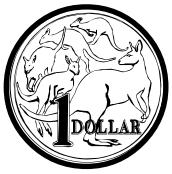	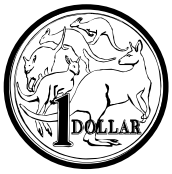	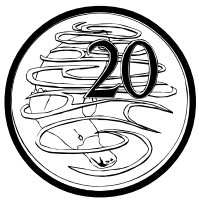		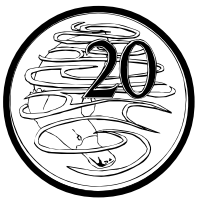	
$ 3.75	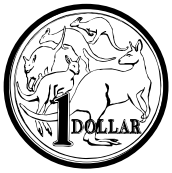	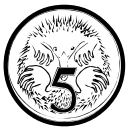	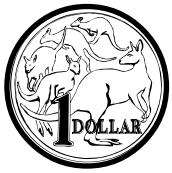	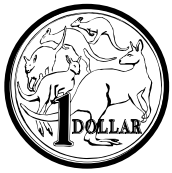		

interactiveResources
www.interactive-resources.co.uk