# Mystery Money Grid (Australian Coins)

## Can you work out what the missing coins are?

| | $ 2.15 | $ 1.55 | $ 3.75 | $ 2.15 | $ 3.30 | $ 3.65 |
|---|---|---|---|---|---|---|
| $ 2.00 | 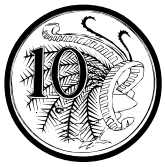 | 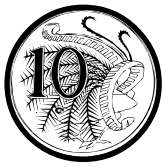 | 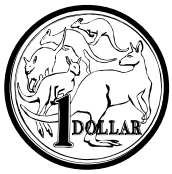 | | | 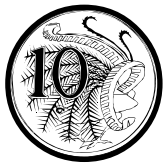 |
| $ 3.60 | 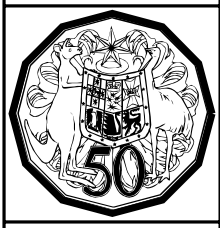 | 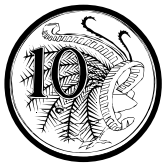 | | 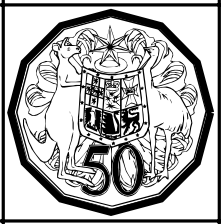 | | 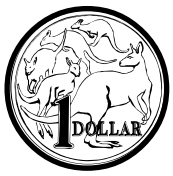 |
| $ 3.10 | 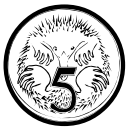 | 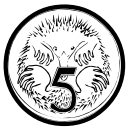 | | 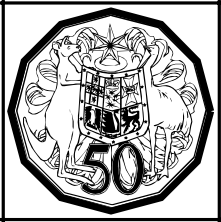 | 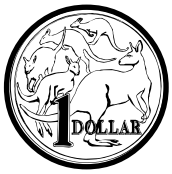 | |
| $ 2.80 | 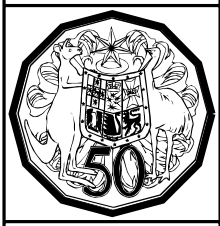 | | | 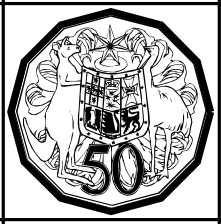 | 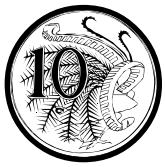 | 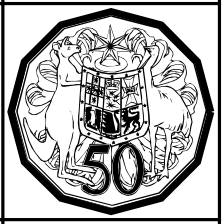 |
| $ 1.75 | 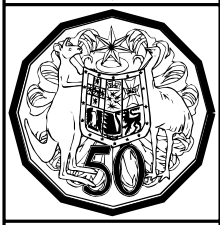 | | 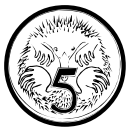 | 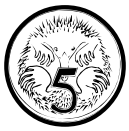 | | 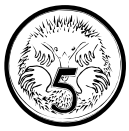 |
| $ 3.30 | 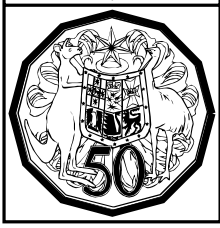 | 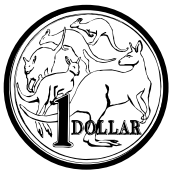 | 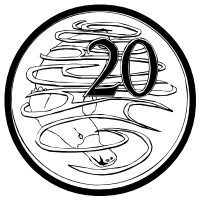 | | | 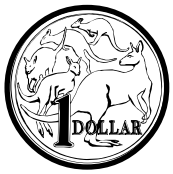 |

interactiveResources
www.interactive-resources.co.uk