Mystery Money Grid (Australian Coins)

Can you work out what the missing coins are?

	$ 2.30	$ 1.00	$ 2.80	$ 3.30	$ 2.70	$ 2.20
$ 0.70		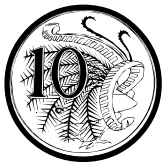	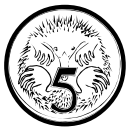		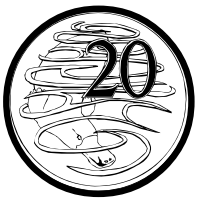	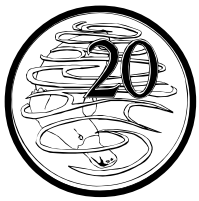
$ 3.20	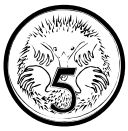	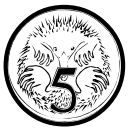		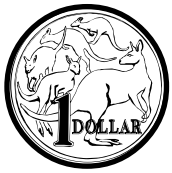	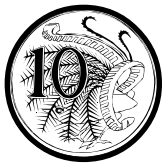	
$ 2.05	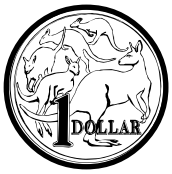		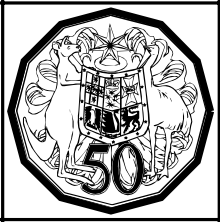	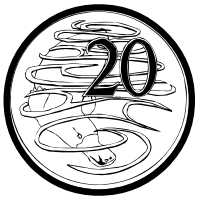	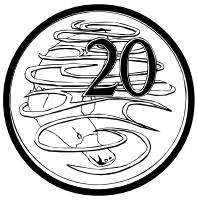	
$ 3.30	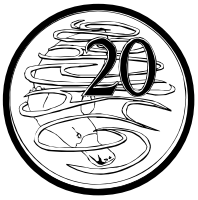			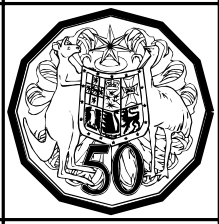	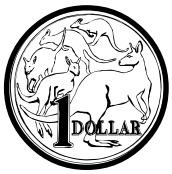	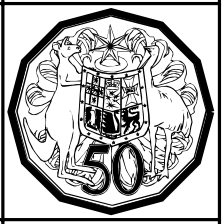
$ 1.95	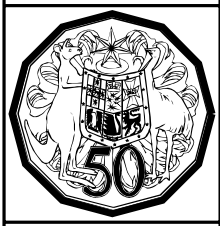	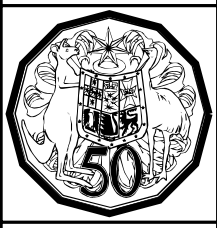	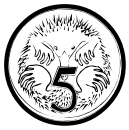	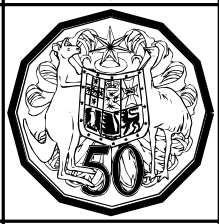		
$ 3.10	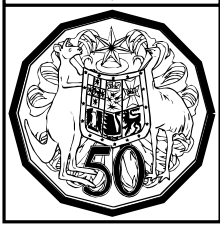		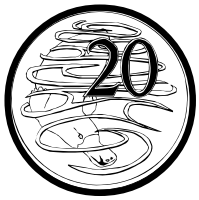	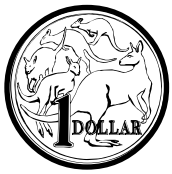		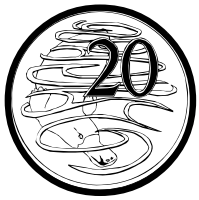

interactiveResources
www.interactive-resources.co.uk