Mystery Money Grid (Australian Coins)

Can you work out what the missing coins are?

	$ 4.30	$ 5.15	$ 6.20	$ 3.80	$ 6.80	$ 4.40
$ 7.15			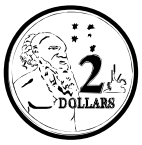	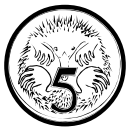	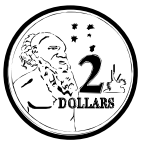	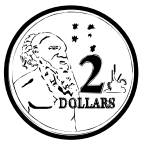
$ 2.85	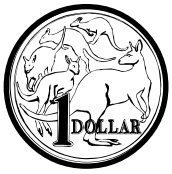			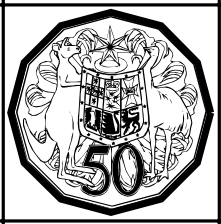	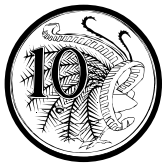	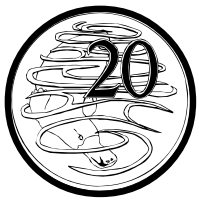
$ 8.20		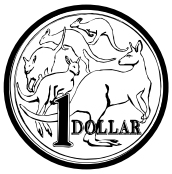	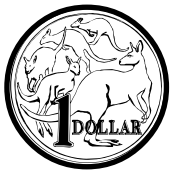	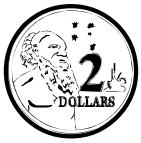		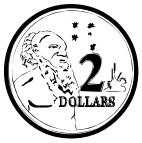
$ 4.75	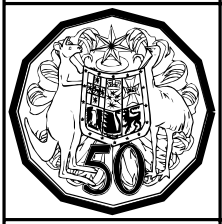	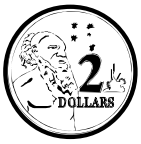	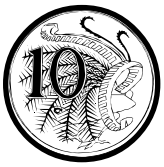			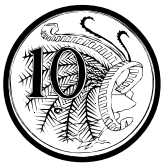
$ 4.35		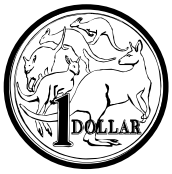		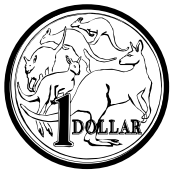	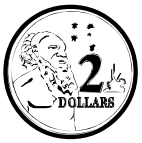	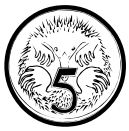
$ 3.35	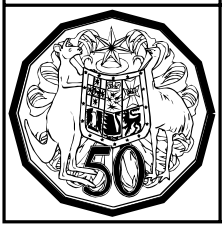	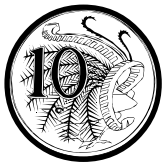	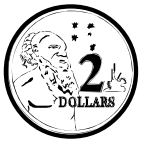			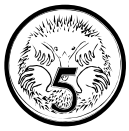

interactiveResources
www.interactive-resources.co.uk