Mystery Money Grid (Australian Coins)

Can you work out what the missing coins are?

	$ 6.10	$ 4.80	$ 4.45	$ 3.80	$ 3.80	$ 4.15
$ 7.70		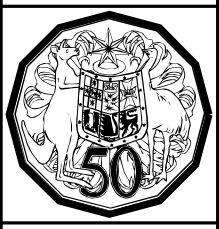	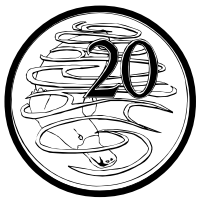	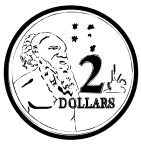		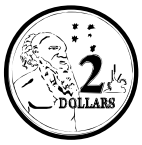
$ 2.80	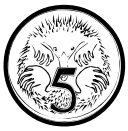	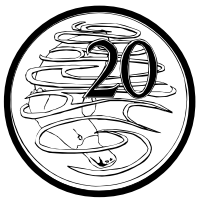		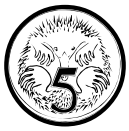		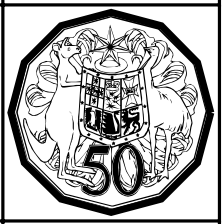
$ 5.60		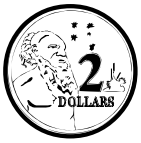	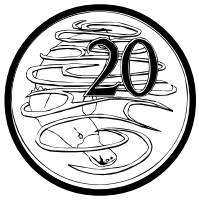	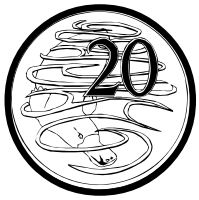		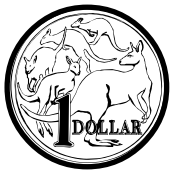
$ 4.20	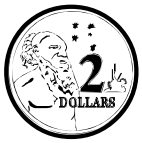	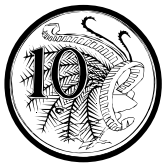		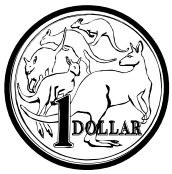		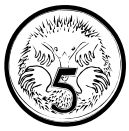
$ 3.55		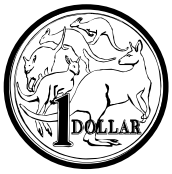		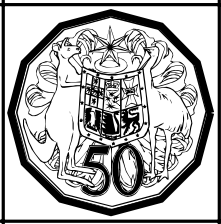	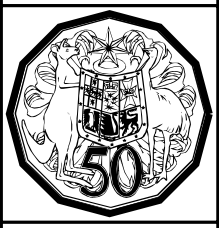	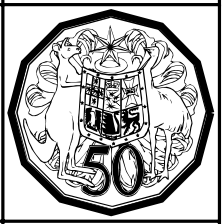
$ 3.25	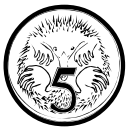	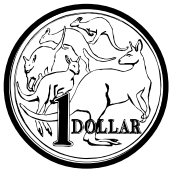		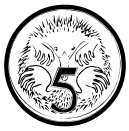		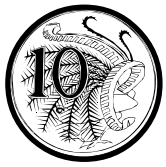

interactiveResources
www.interactive-resources.co.uk