Mystery Money Grid (Australian Coins)

Can you work out what the missing coins are?

	$ 4.15	$ 6.30	$ 4.20	$ 3.90	$ 2.70	$ 3.55
$ 3.85	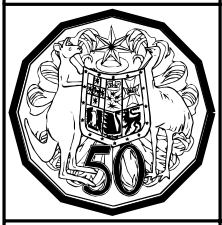	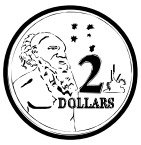	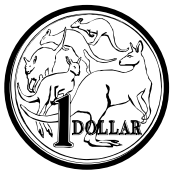			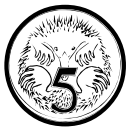
$ 3.70			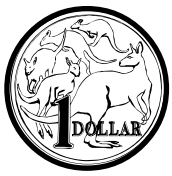	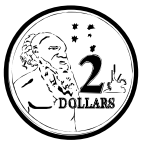	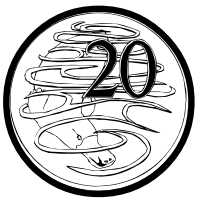	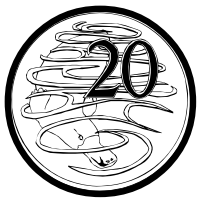
$ 4.20	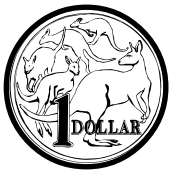	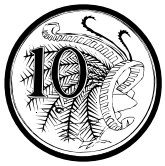	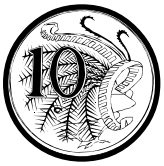		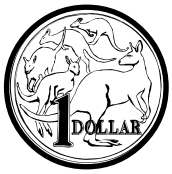	
$ 5.40		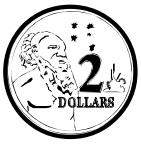	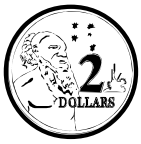	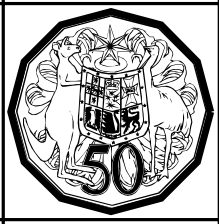		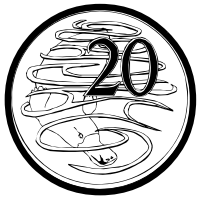
$ 6.25	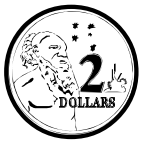		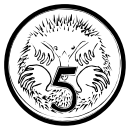		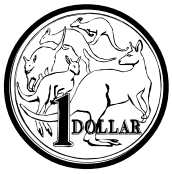	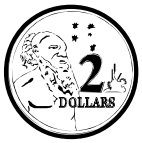
$ 1.40	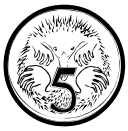		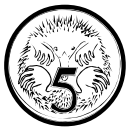		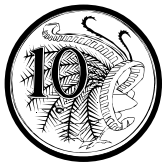	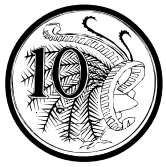

interactiveResources
www.interactive-resources.co.uk