Mystery Money Grid (Australian Coins)

Can you work out what the missing coins are?

	$ 0.50	$ 0.80	$ 0.80	$ 0.80	$ 0.70	$ 0.65
$ 0.70	10	20	20		10	
$ 0.60	10	5	20		5	
$ 0.75	5		5	5	20	
$ 0.50	5	5		20	5	
$ 1.10	10		20	20	20	
$ 0.60	10			20	10	5

interactiveResources
www.interactive-resources.co.uk