Mystery Money Grid (Australian Coins)

Can you work out what the missing coins are?

	$ 0.65	$ 0.60	$ 0.50	$ 0.75	$ 0.55	$ 0.60
$ 0.75	10			20	5	10
$ 0.40	10		5	5	5	
$ 0.45		5	5	10	10	
$ 0.80			5	20	5	10
$ 0.75		10	5	10	20	
$ 0.50	10	5	10			5

interactiveResources
www.interactive-resources.co.uk