Mystery Money Grid (Australian Coins)

Can you work out what the missing coins are?

	$ 0.50	$ 1.05	$ 2.00	$ 0.70	$ 0.85	$ 1.55
$ 1.80	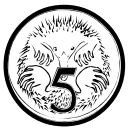	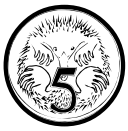	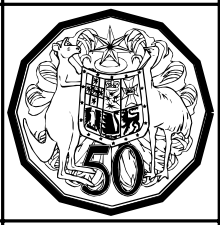			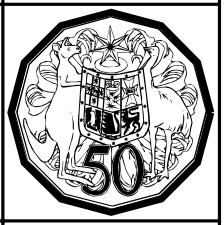
$ 0.50			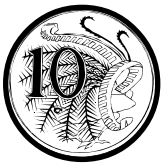	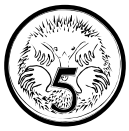	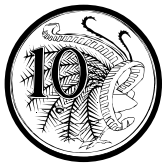	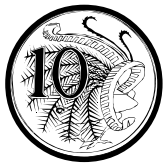
$ 1.40	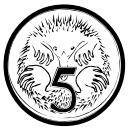		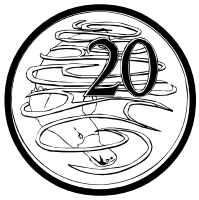	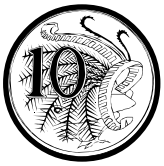		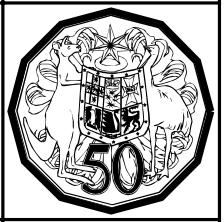
$ 0.60	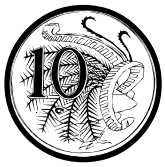		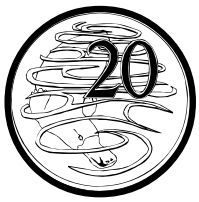	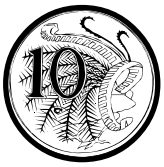		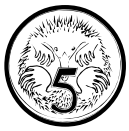
$ 1.10		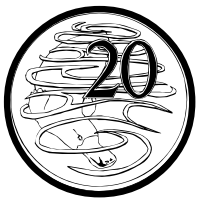	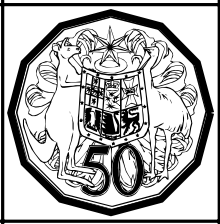	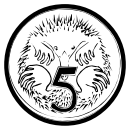	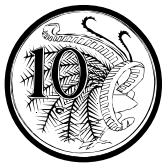	
$ 1.25		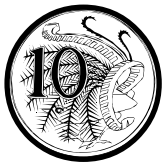	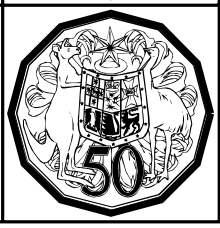		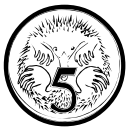	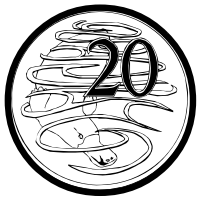

interactiveResources
www.interactive-resources.co.uk