Mystery Money Grid (Australian Coins)

Can you work out what the missing coins are?

	$ 2.30	$ 2.10	$ 0.90	$ 0.95	$ 1.00	$ 0.95
$ 1.00	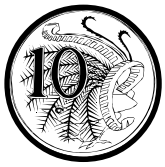	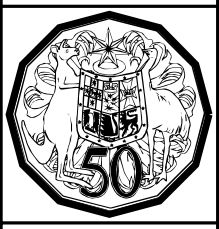	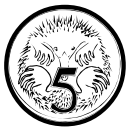	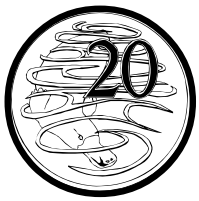		
$ 0.90	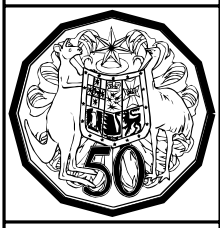	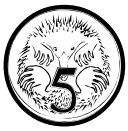			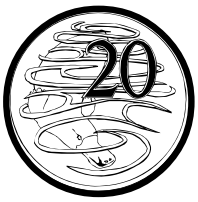	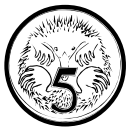
$ 0.95	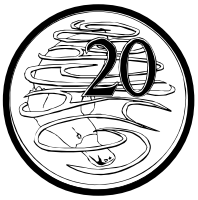	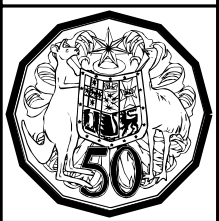		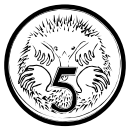	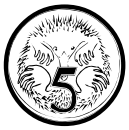	
$ 1.75	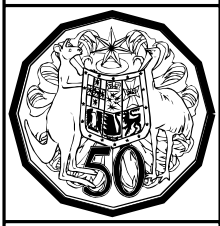		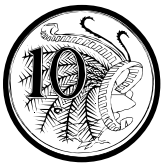		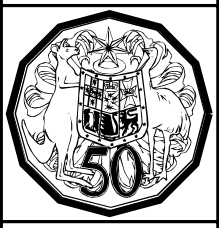	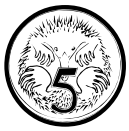
$ 1.85			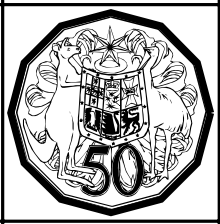	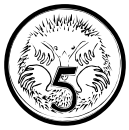	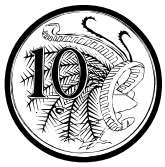	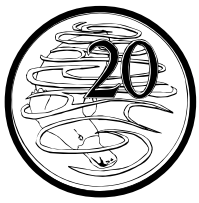
$ 1.75		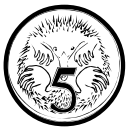	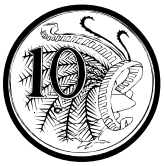		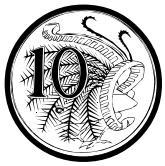	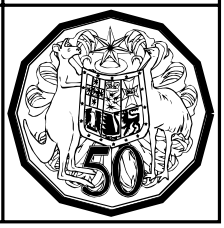

interactiveResources
www.interactive-resources.co.uk