Mystery Money Grid (Australian Coins)

Can you work out what the missing coins are?

	$ 0.85	$ 1.55	$ 0.85	$ 1.35	$ 1.30	$ 1.80
$ 1.15	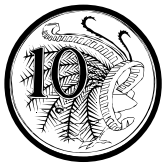	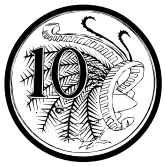	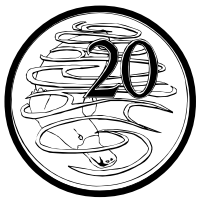	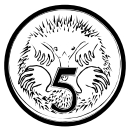		
$ 1.85	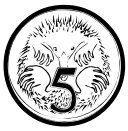	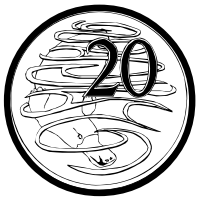		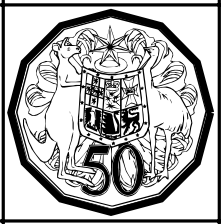		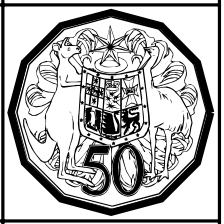
$ 1.15		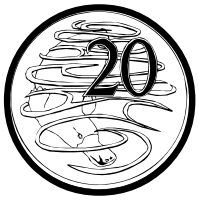	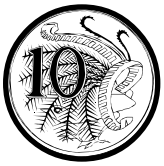	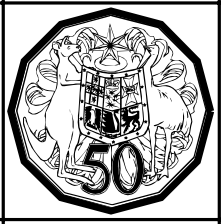	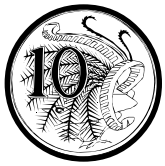	
$ 1.40	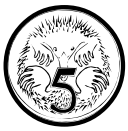	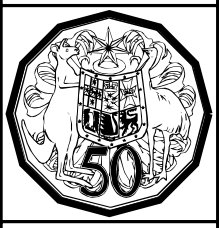		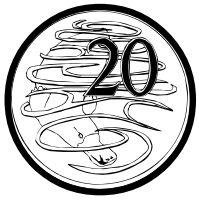	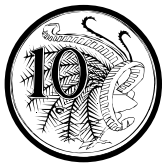	
$ 0.65		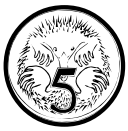		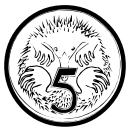	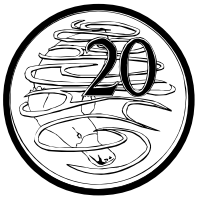	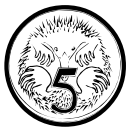
$ 1.50	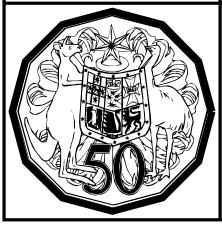	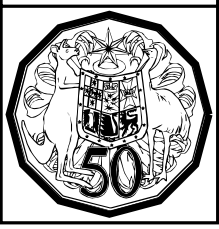			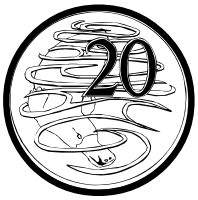	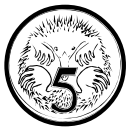

interactiveResources
www.interactive-resources.co.uk