Mystery Money Grid (Canadian Coins)

Can you work out what the missing coins are?

	$ 5.35	$ 5.55	$ 5.40	$ 6.35	$ 5.40	$ 2.45
$ 7.50	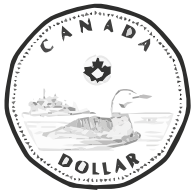	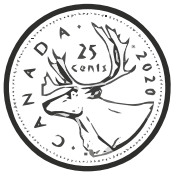			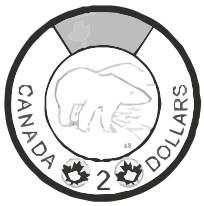	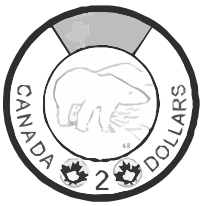
$ 4.35	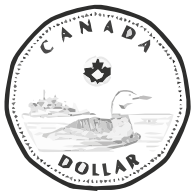	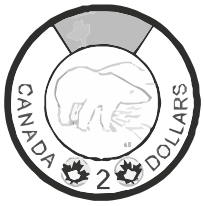		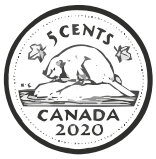	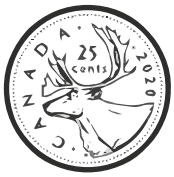	
$ 7.50	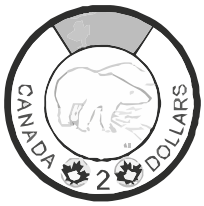	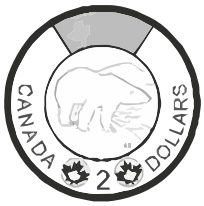		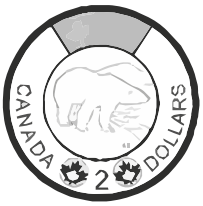		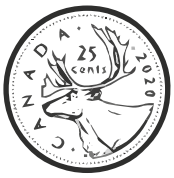
$ 6.15			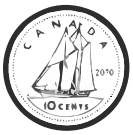	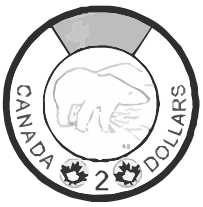	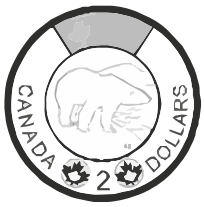	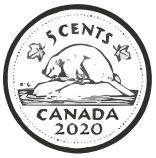
$ 2.50	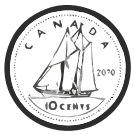	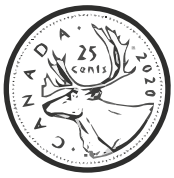	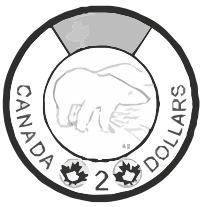			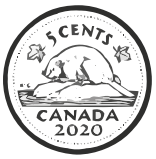
$ 2.50		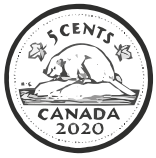	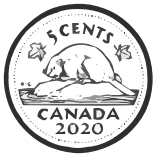		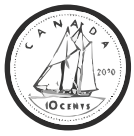	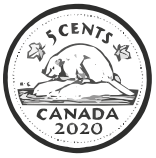

interactiveResources
www.interactive-resources.co.uk