Mystery Money Grid (Canadian Coins)

Can you work out what the missing coins are?

	$ 4.50	$ 4.25	$ 1.65	$ 2.85	$ 1.95	$ 5.35
$ 2.60	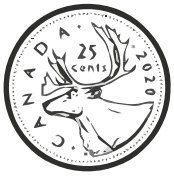	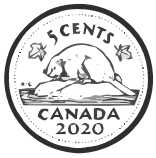		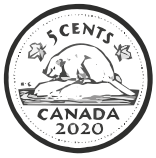		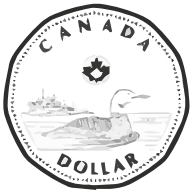
$ 3.70		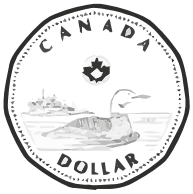		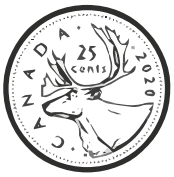	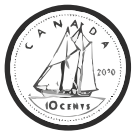	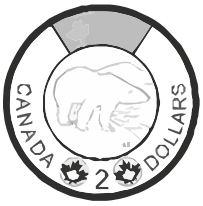
$ 1.85	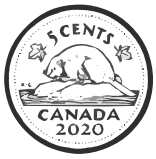			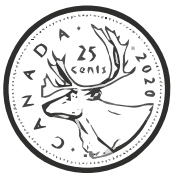	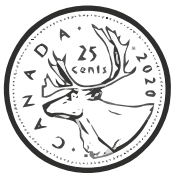	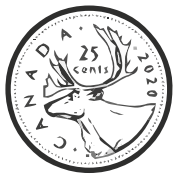
$ 5.55		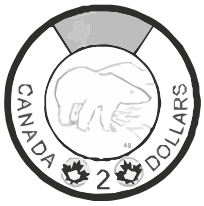	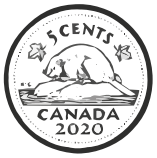		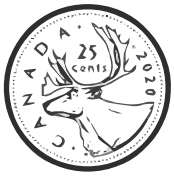	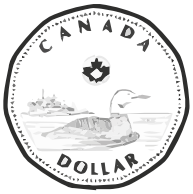
$ 1.60	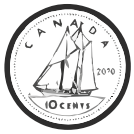	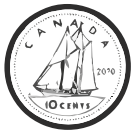	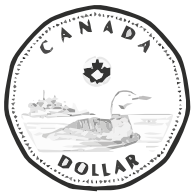		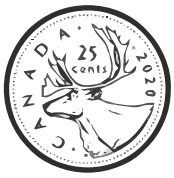	
$ 5.25		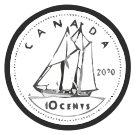	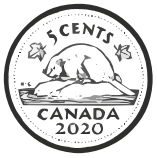	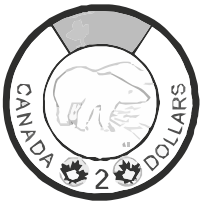	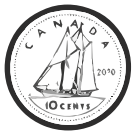	

interactiveResources
www.interactive-resources.co.uk