Mystery Money Grid (Canadian Coins)

Can you work out what the missing coins are?

	$ 2.30	$ 5.25	$ 5.30	$ 4.45	$ 3.40	$ 1.40
$ 3.30	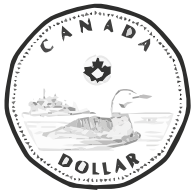		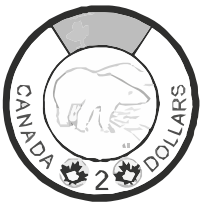		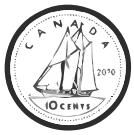	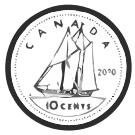
$ 3.55		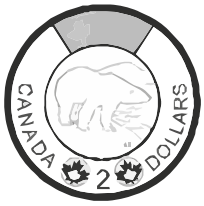	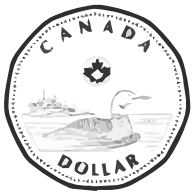		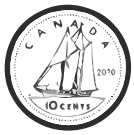	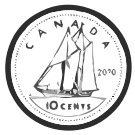
$ 2.35		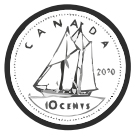		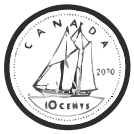	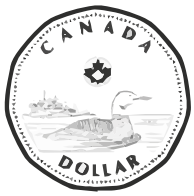	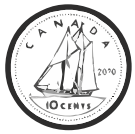
$ 7.10	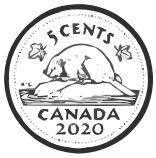	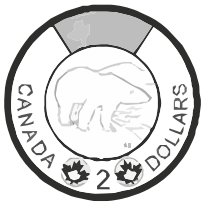	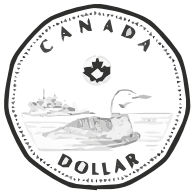		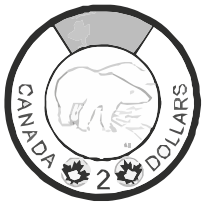	
$ 3.30		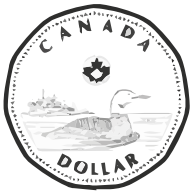	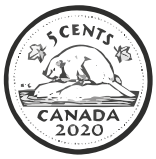		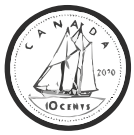	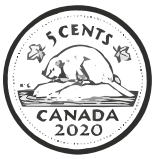
$ 2.50	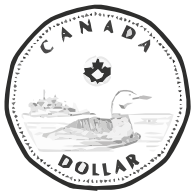		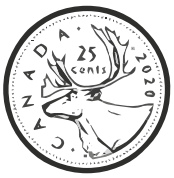	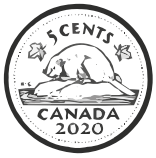		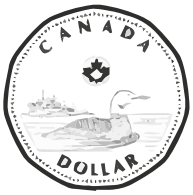

interactiveResources
www.interactive-resources.co.uk