Mystery Money Grid (Canadian Coins)

Can you work out what the missing coins are?

	$ 0.55	$ 0.45	$ 0.55	$ 0.45	$ 0.45	$ 0.45
$ 0.45	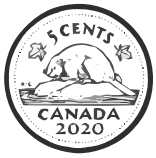		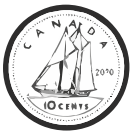	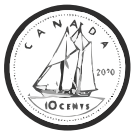	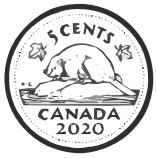	
$ 0.45		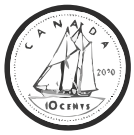	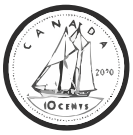	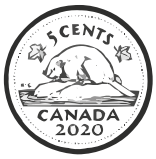		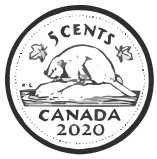
$ 0.50	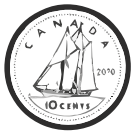	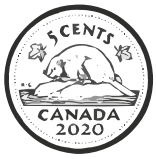	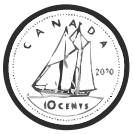	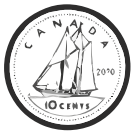		
$ 0.55	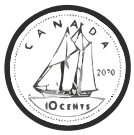	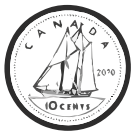		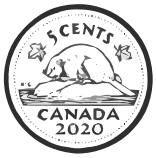		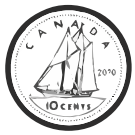
$ 0.45	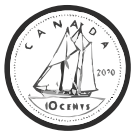	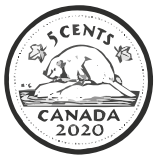	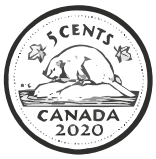	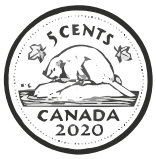		
$ 0.50	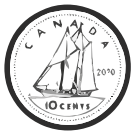	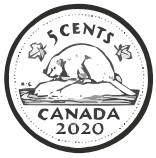	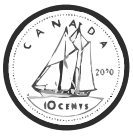		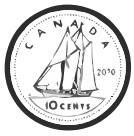	

interactiveResources
www.interactive-resources.co.uk