Mystery Money Grid (Canadian Coins)

Can you work out what the missing coins are?

	$ 0.85	$ 0.75	$ 0.70	$ 0.35	$ 0.80	$ 0.85
$ 0.65	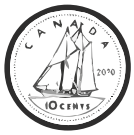	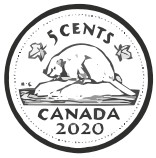		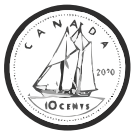	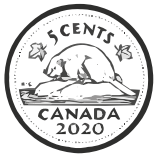	
$ 0.80			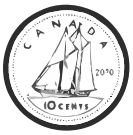	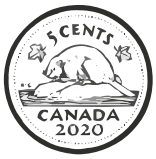	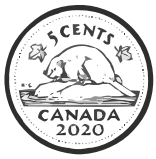	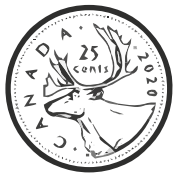
$ 0.95	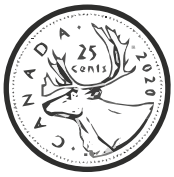		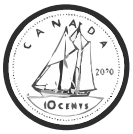	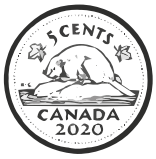	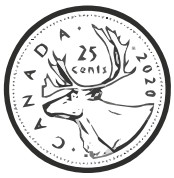	
$ 0.40	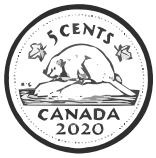	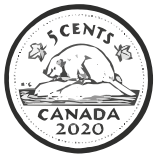			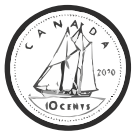	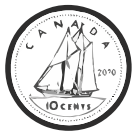
$ 0.50	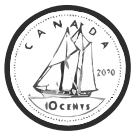	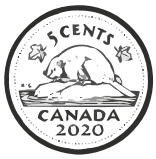	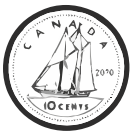	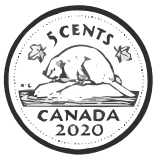		
$ 1.00	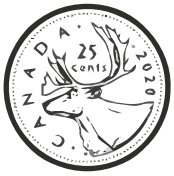	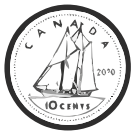		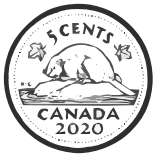		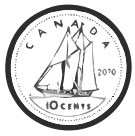

interactiveResources
www.interactive-resources.co.uk