Mystery Money Grid (Canadian Coins)

Can you work out what the missing coins are?

	$ 1.35	$ 0.65	$ 1.15	$ 0.90	$ 0.50	$ 0.35
$ 0.95	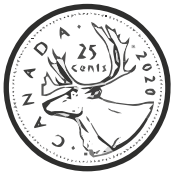	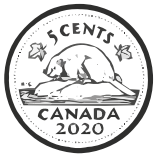		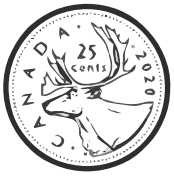		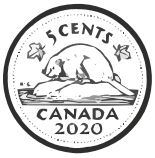
$ 0.75	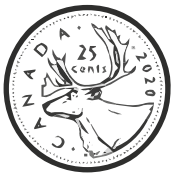	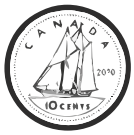	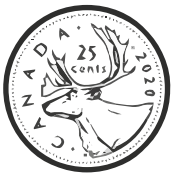			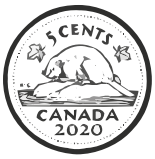
$ 1.00	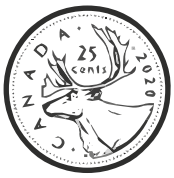	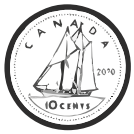			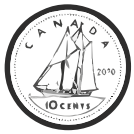	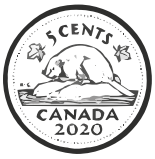
$ 0.65		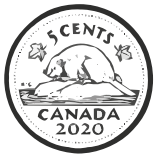	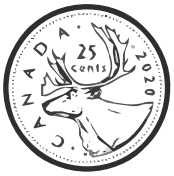		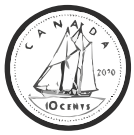	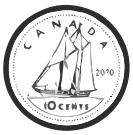
$ 0.65	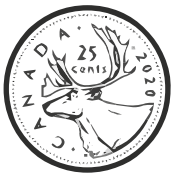	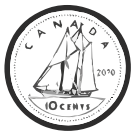	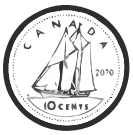			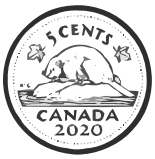
$ 0.90		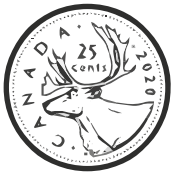	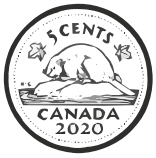	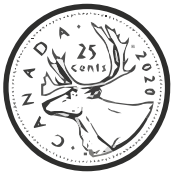	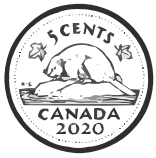	

interactiveResources
www.interactive-resources.co.uk