Mystery Money Grid (Canadian Coins)

Can you work out what the missing coins are?

	$ 1.00	$ 0.80	$ 1.10	$ 1.10	$ 0.45	$ 0.95
$ 1.00	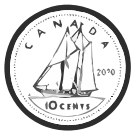	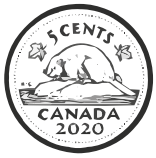	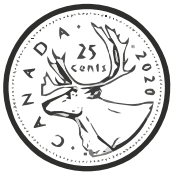			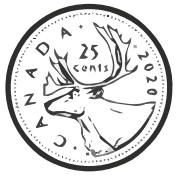
$ 0.75		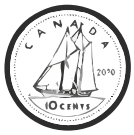	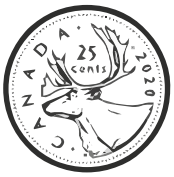		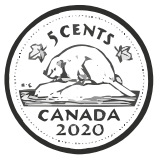	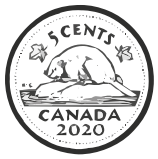
$ 0.65	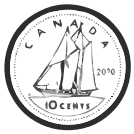	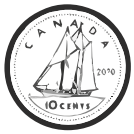		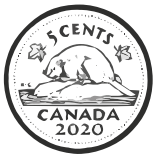	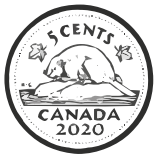	
$ 0.70	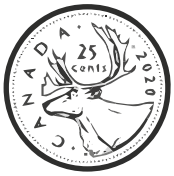	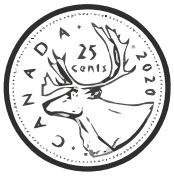	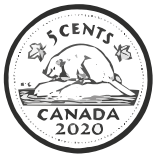		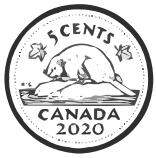	
$ 1.35	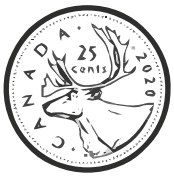	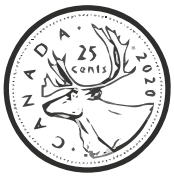	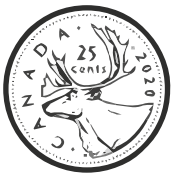	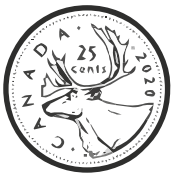		
$ 0.95	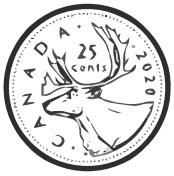		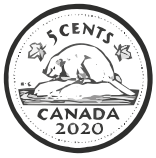	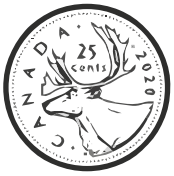	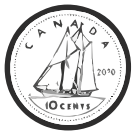	

interactiveResources
www.interactive-resources.co.uk