Mystery Money Grid (Canadian Coins)

Can you work out what the missing coins are?

	$ 3.20	$ 0.75	$ 2.65	$ 1.60	$ 0.75	$ 2.55
$ 2.70	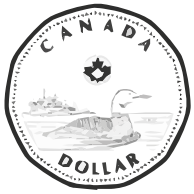	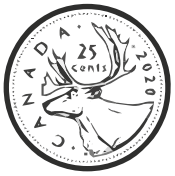	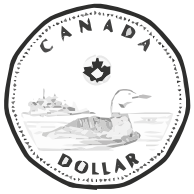		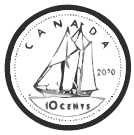	
$ 1.90	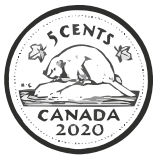			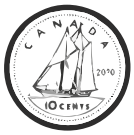	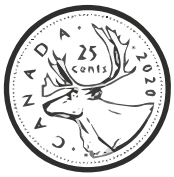	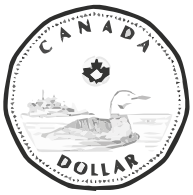
$ 0.50	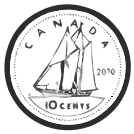	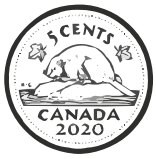		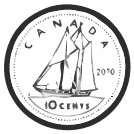		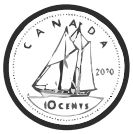
$ 3.40	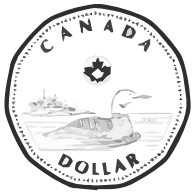	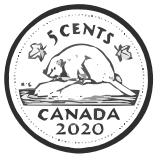		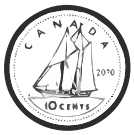		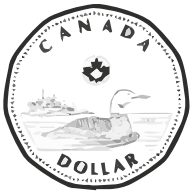
$ 1.45	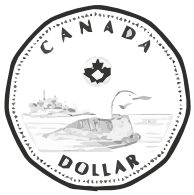		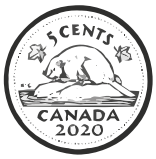		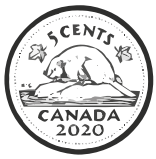	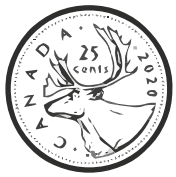
$ 1.55	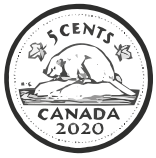	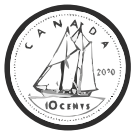			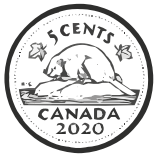	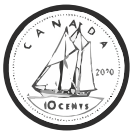

interactiveResources
www.interactive-resources.co.uk