Mystery Money Grid (Canadian Coins)

Can you work out what the missing coins are?

	$ 2.30	$ 0.65	$ 1.35	$ 2.05	$ 0.75	$ 1.45
$ 0.65	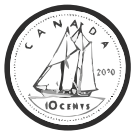		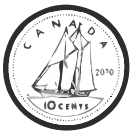		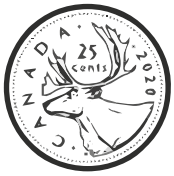	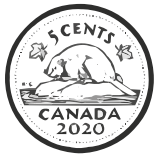
$ 3.40	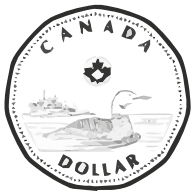	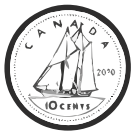		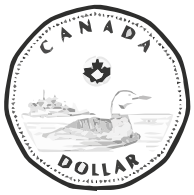	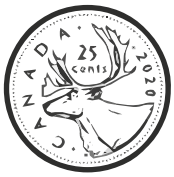	
$ 0.65	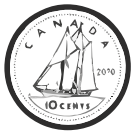	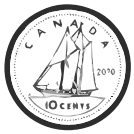	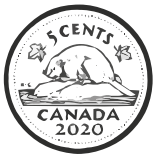		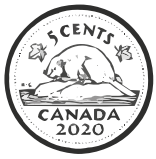	
$ 0.80			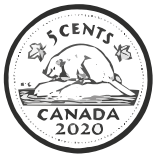	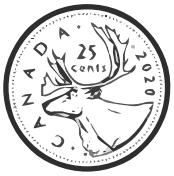	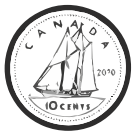	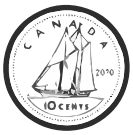
$ 0.60		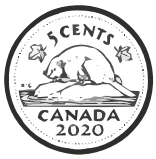	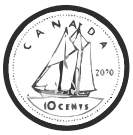		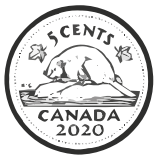	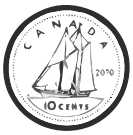
$ 2.45		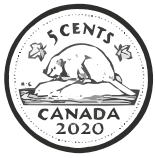		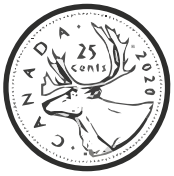	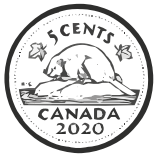	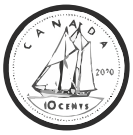

interactiveResources
www.interactive-resources.co.uk