# Mystery Money Grid (US Coins)

## Can you work out what the missing coins are?

| | $ 0.33 | $ 0.45 | $ 0.26 | $ 0.45 | $ 0.18 | $ 0.41 |
|---|---|---|---|---|---|---|
| $ 0.50 | | 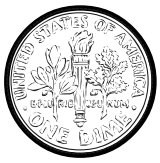 | 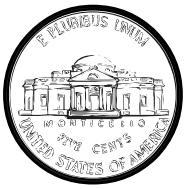 | 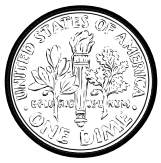 | 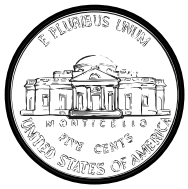 | |
| $ 0.22 | 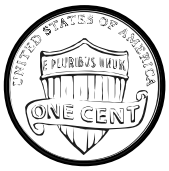 | 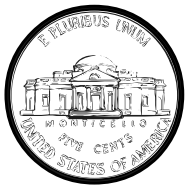 | 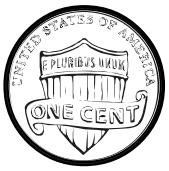 | | | 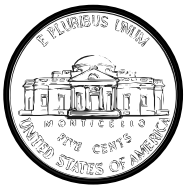 |
| $ 0.41 | 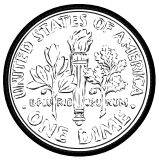 | | 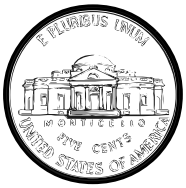 | | 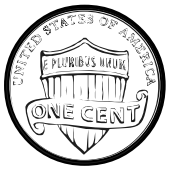 | 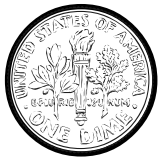 |
| $ 0.32 | | 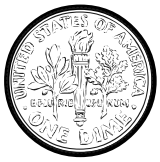 | | 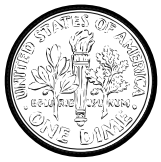 | 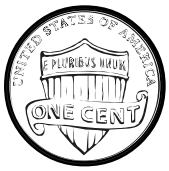 | 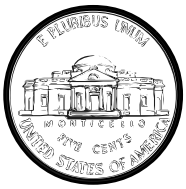 |
| $ 0.22 | 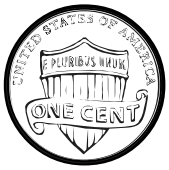 | | | 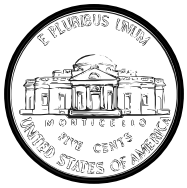 | 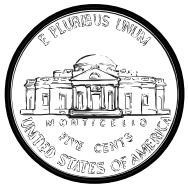 | 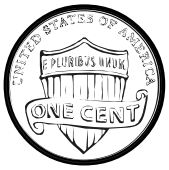 |
| $ 0.41 | 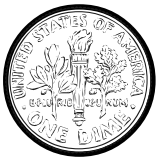 | | 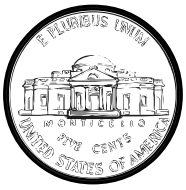 | | 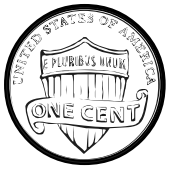 | 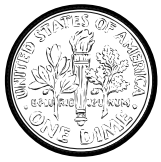 |