Mystery Money Grid (US Coins)

Can you work out what the missing coins are?

	$ 0.18	$ 0.23	$ 0.41	$ 0.22	$ 0.46	$ 0.32
$ 0.32	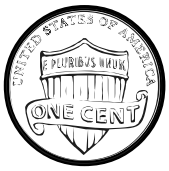	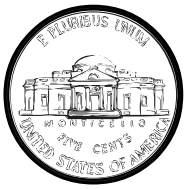		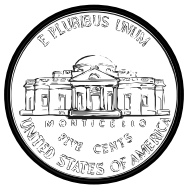		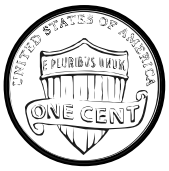
$ 0.14	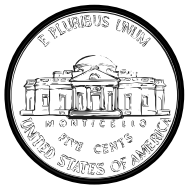			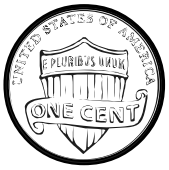	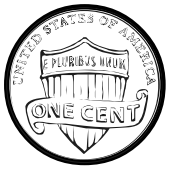	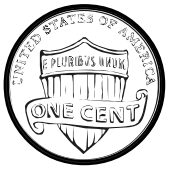
$ 0.23	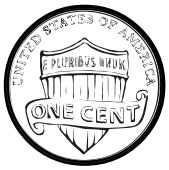	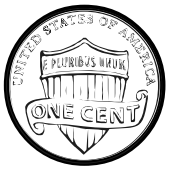	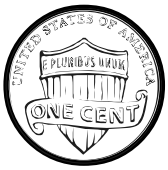	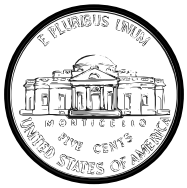		
$ 0.36	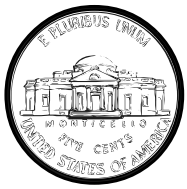		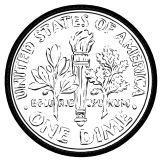		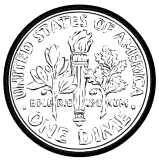	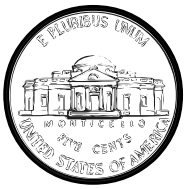
$ 0.46	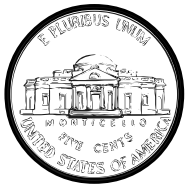	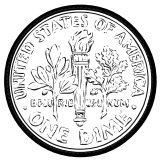			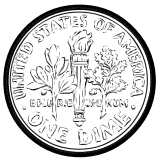	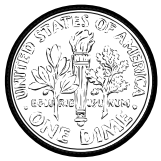
$ 0.31	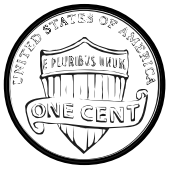			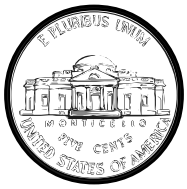	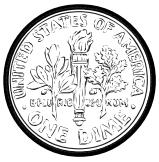	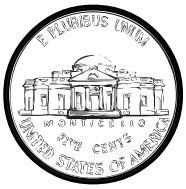

interactiveResources
www.interactive-resources.co.uk