Mystery Money Grid (US Coins)

Can you work out what the missing coins are?

	$ 0.52	$ 0.52	$ 0.82	$ 0.81	$ 0.22	$ 0.56
$ 0.71	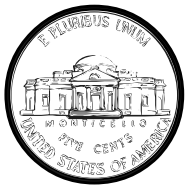	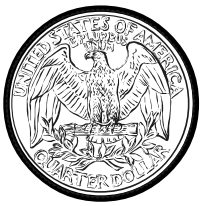		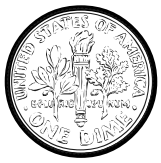		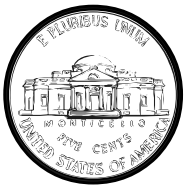
$ 0.32	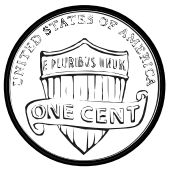	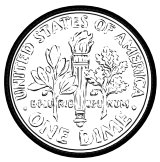	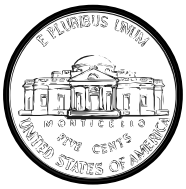		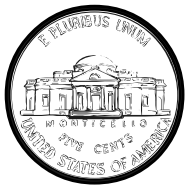	
$ 0.43	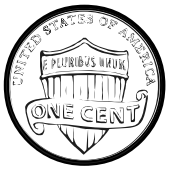	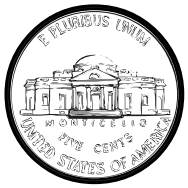	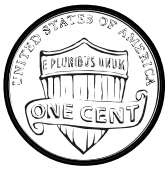		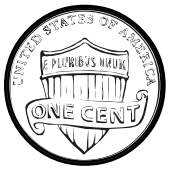	
$ 0.52		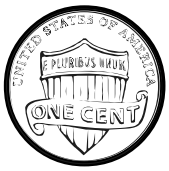	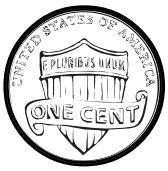		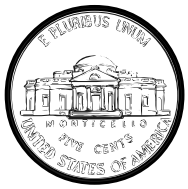	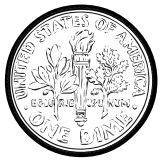
$ 0.65	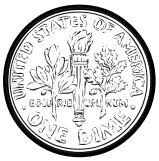		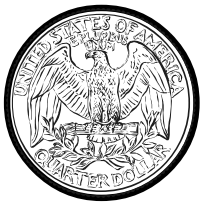	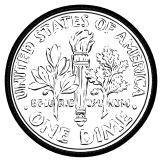		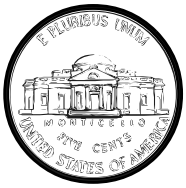
$ 0.82		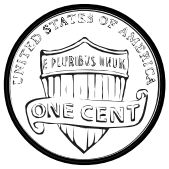	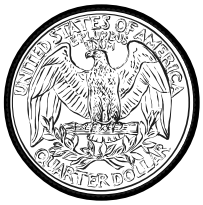	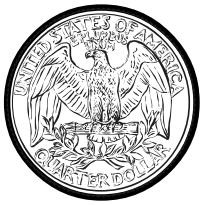	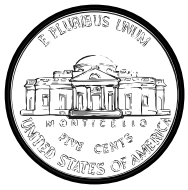	

interactiveResources
www.interactive-resources.co.uk