Mystery Money Grid (US Coins)

Can you work out what the missing coins are?

	$ 0.52	$ 0.76	$ 0.91	$ 0.76	$ 0.66	$ 0.76
$ 0.61	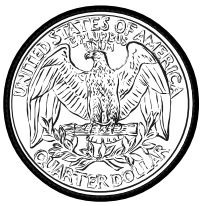	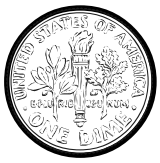		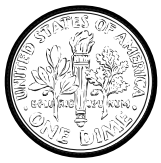		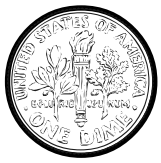
$ 0.23	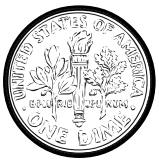	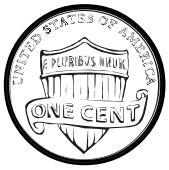			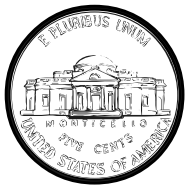	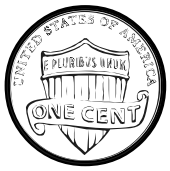
$ 0.66		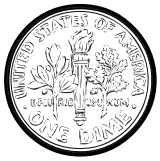		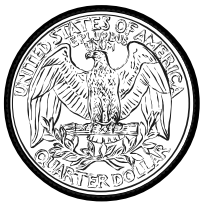	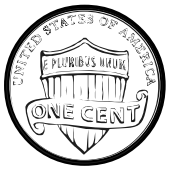	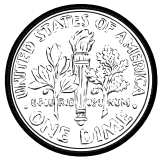
$ 1.11		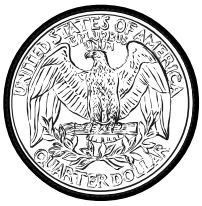	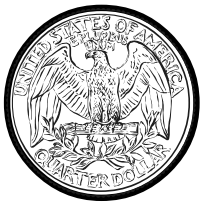	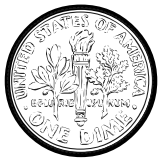		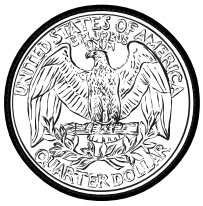
$ 0.86	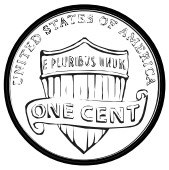	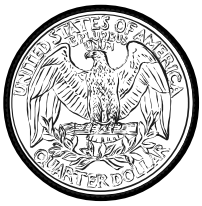		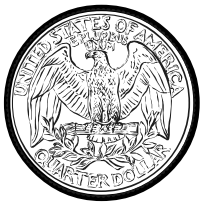	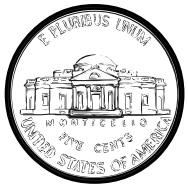	
$ 0.90	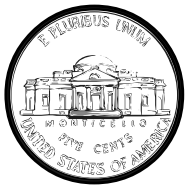	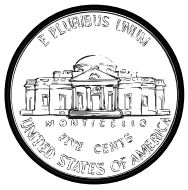		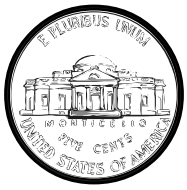	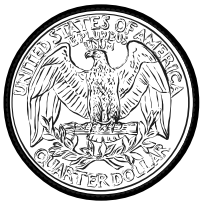	

interactiveResources
www.interactive-resources.co.uk