Mystery Money Grid

Can you work out what the missing coins are?

	£3.20	£1.49	£2.42	£2.18	£1.34	£2.13
£2.91	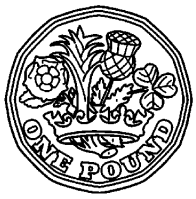		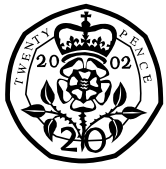	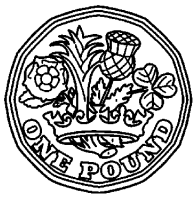		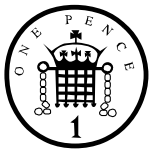
£2.28	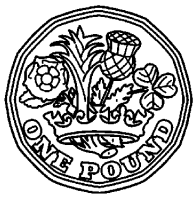		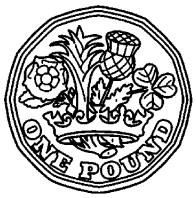		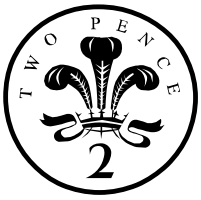	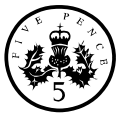
£1.68	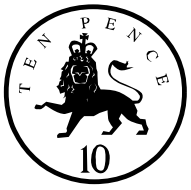	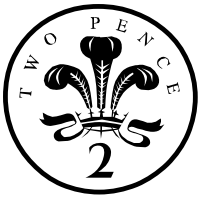		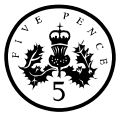	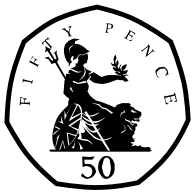	
£3.13	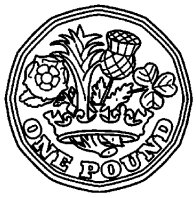	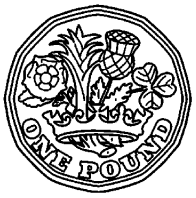		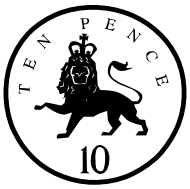		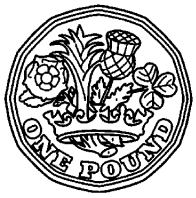
£0.44	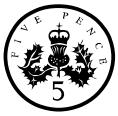	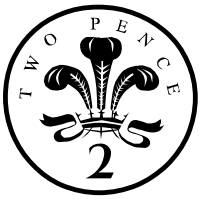	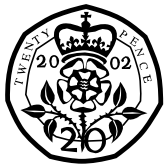			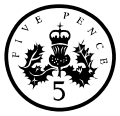
£2.32			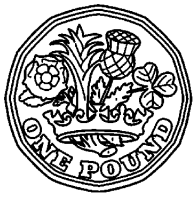	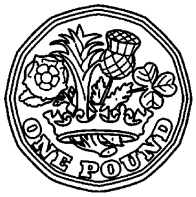	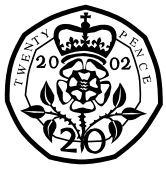	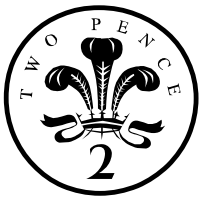

interactiveResources
www.interactive-resources.co.uk

Mystery Money Grid

Can you work out what the missing coins are?

	£3.20	£1.49	£2.42	£2.18	£1.34	£2.13
£2.91	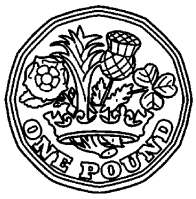	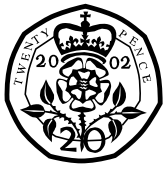	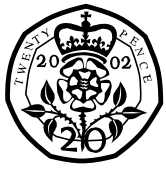	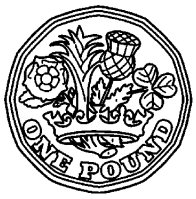	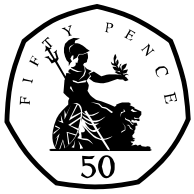	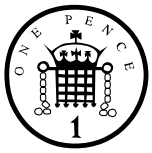
£2.28	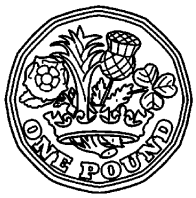	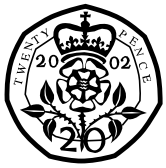	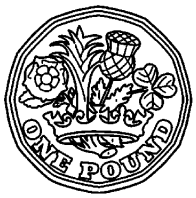	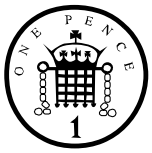	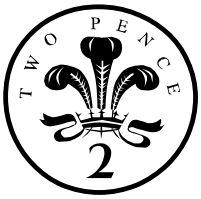	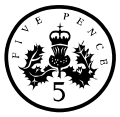
£1.68	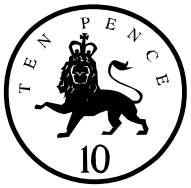	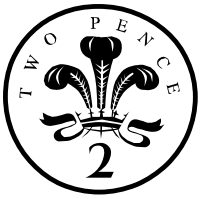	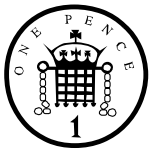	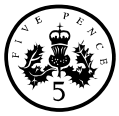	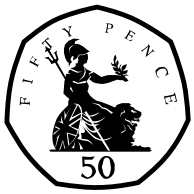	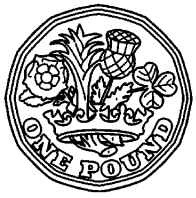
£3.13	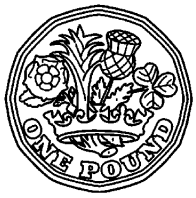	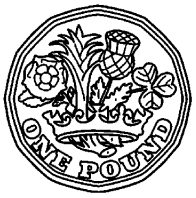	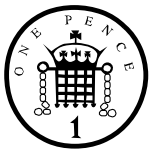	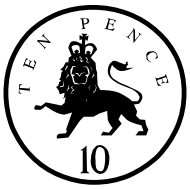	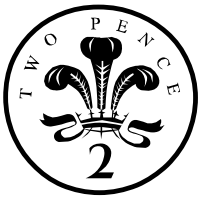	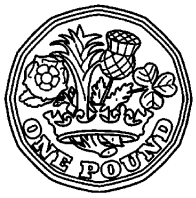
£0.44	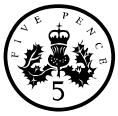	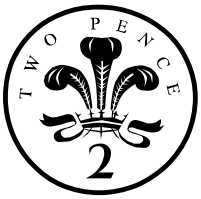	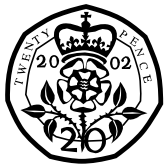	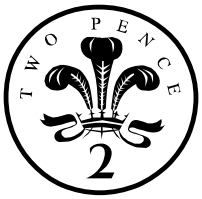	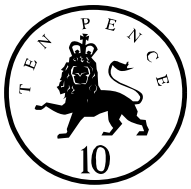	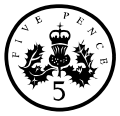
£2.32	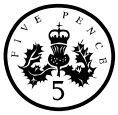	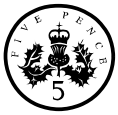	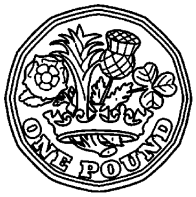	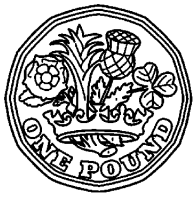	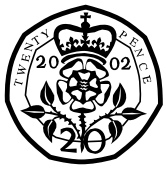	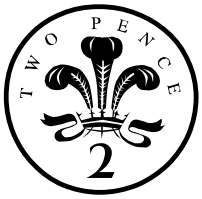

interactiveResources
www.interactive-resources.co.uk