Mystery Money Grid

Can you work out what the missing coins are?

	£0.60	£0.75	£0.84	£1.02	£1.95	£1.74
£1.37	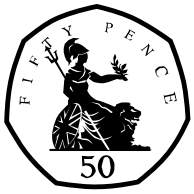	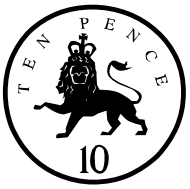		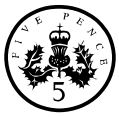	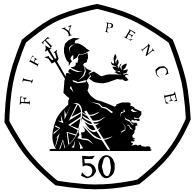	
£0.66	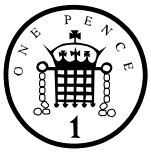		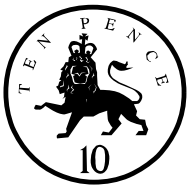		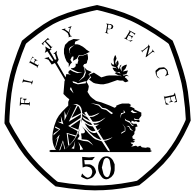	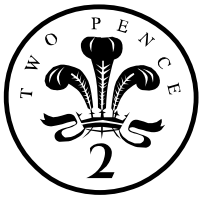
£1.72		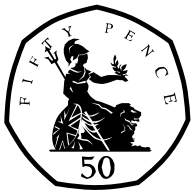	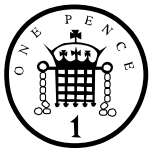	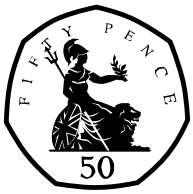	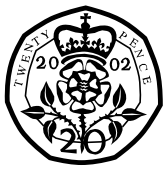	
£0.54	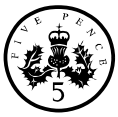	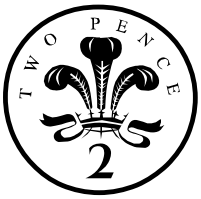	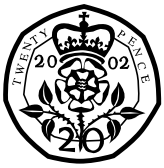		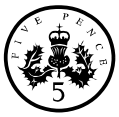	
£0.79		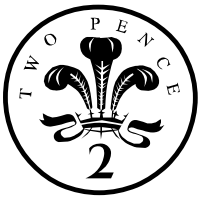	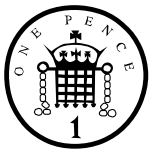	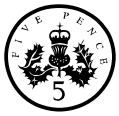	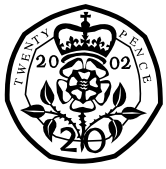	
£1.82	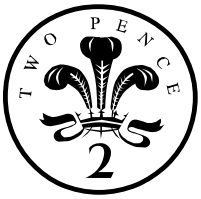			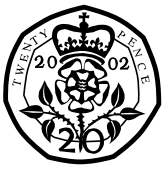	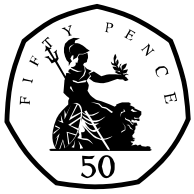	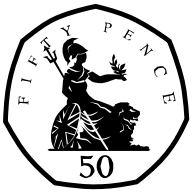

interactiveResources
www.interactive-resources.co.uk

Mystery Money Grid

Can you work out what the missing coins are?

	£0.60	£0.75	£0.84	£1.02	£1.95	£1.74
£1.37	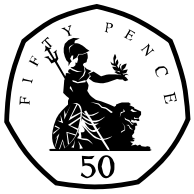	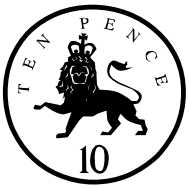	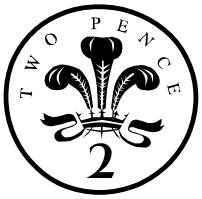	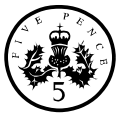	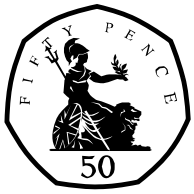	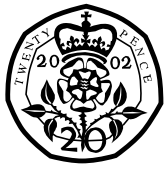
£0.66	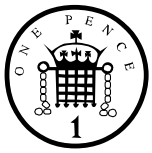	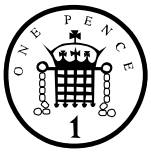	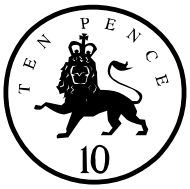	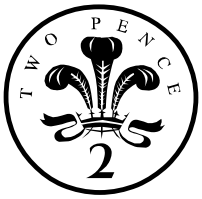	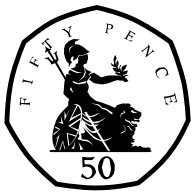	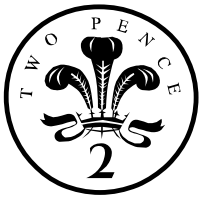
£1.72	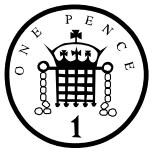	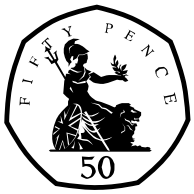	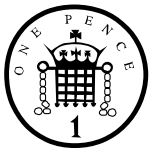	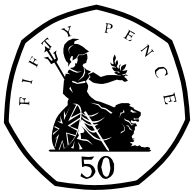	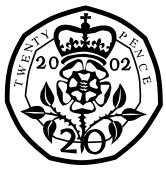	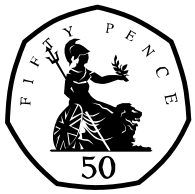
£0.54	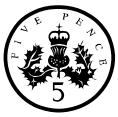	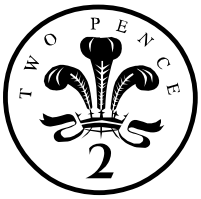	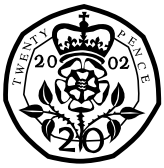	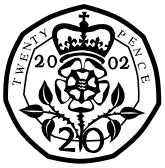	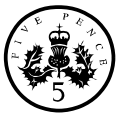	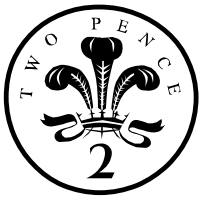
£0.79	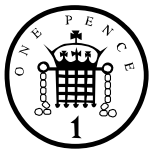	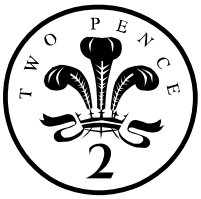	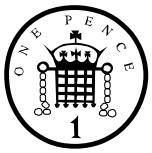	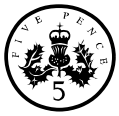	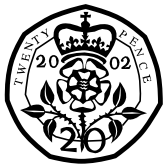	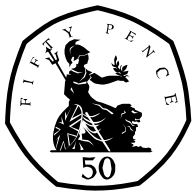
£1.82	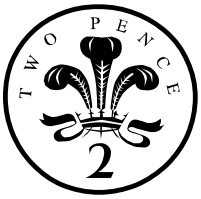	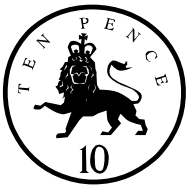	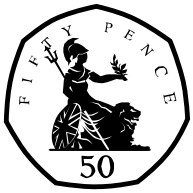	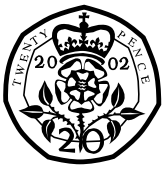	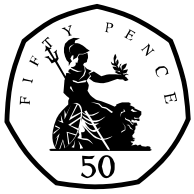	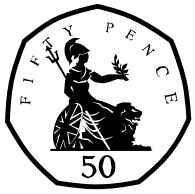

interactiveResources
www.interactive-resources.co.uk