Mystery Money Grid

Can you work out what the missing coins are?

	£0.18	£0.16	£0.14	£0.12	£0.15	£0.20
£0.20	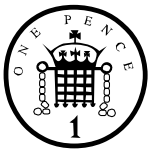	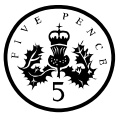	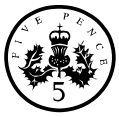	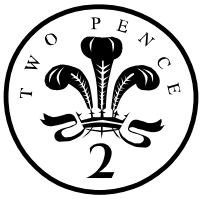		
£0.13		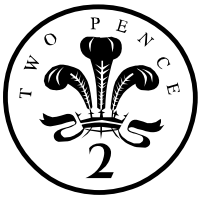	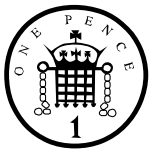		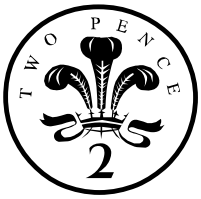	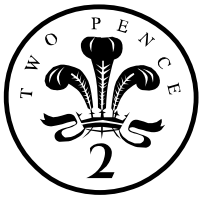
£0.18	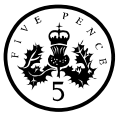		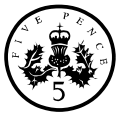	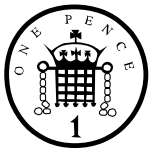		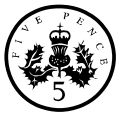
£0.11		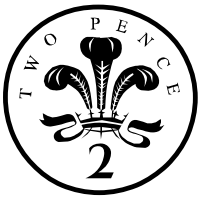	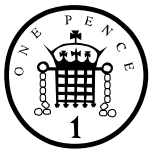		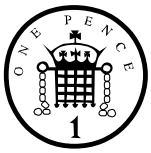	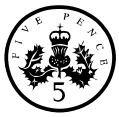
£0.10	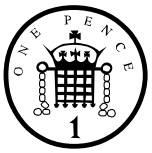	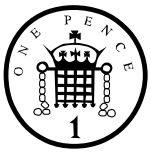	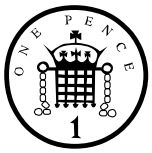		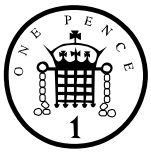	
£0.23		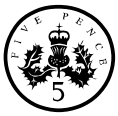	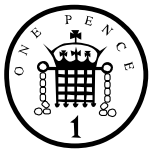		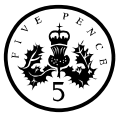	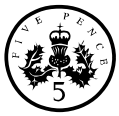

interactiveResources
www.interactive-resources.co.uk

Mystery Money Grid

Can you work out what the missing coins are?

	£0.18	£0.16	£0.14	£0.12	£0.15	£0.20
£0.20	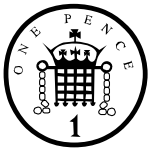	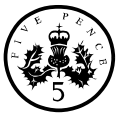	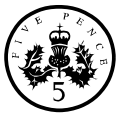	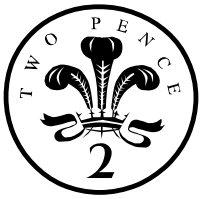	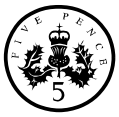	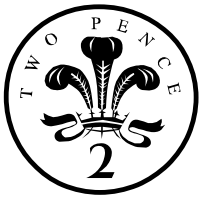
£0.13	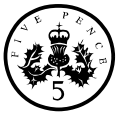	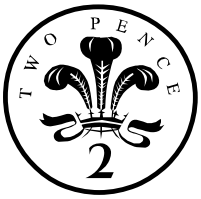	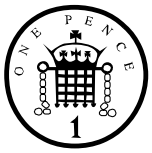	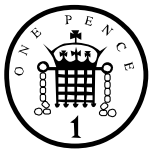	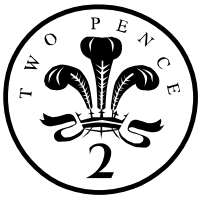	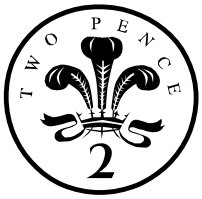
£0.18	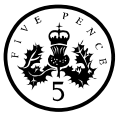	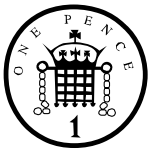	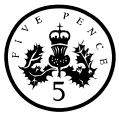	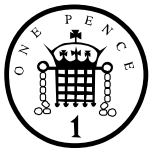	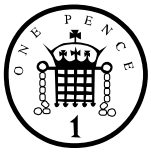	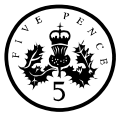
£0.11	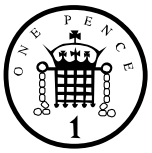	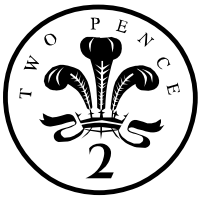	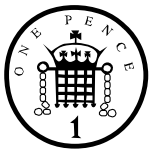	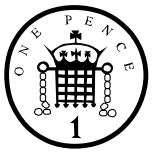	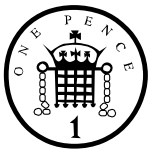	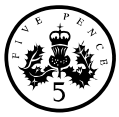
£0.10	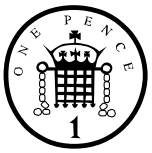	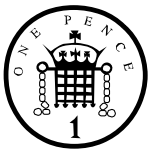	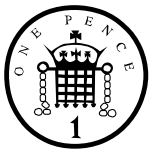	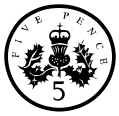	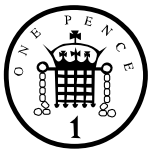	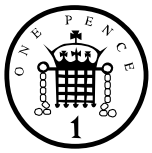
£0.23	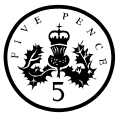	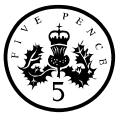	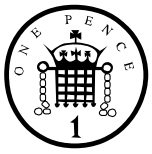	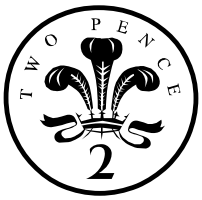	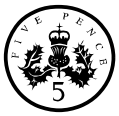	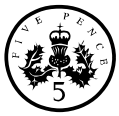

interactiveResources
www.interactive-resources.co.uk