Mystery Money Grid (Euro)

Can you work out what the missing coins are?

	€ 0.92	€ 1.82	€ 1.22	€ 1.41	€ 2.27	€ 1.37
€ 0.68	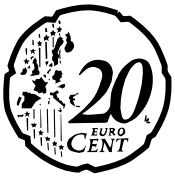	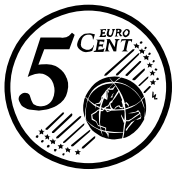	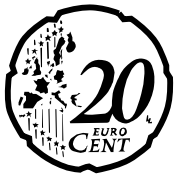	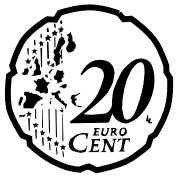		
€ 2.15	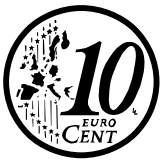			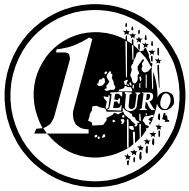	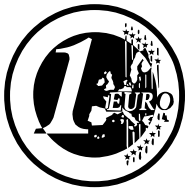	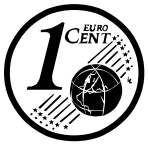
€ 1.65	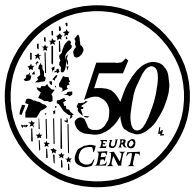	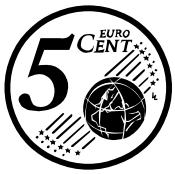	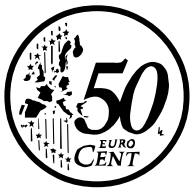		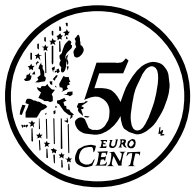	
€ 1.70			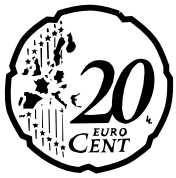	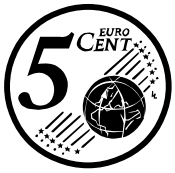	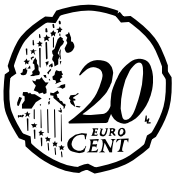	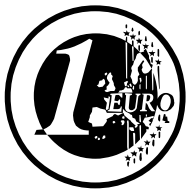
€ 0.97		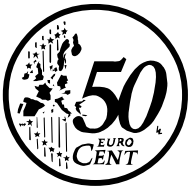	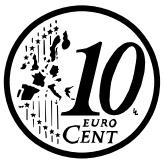		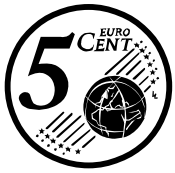	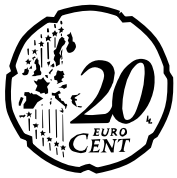
€ 1.86	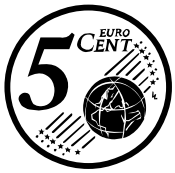	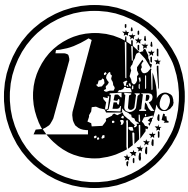	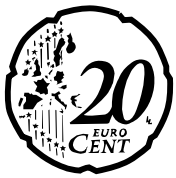	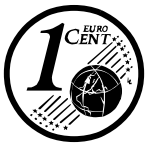		

interactiveResources
www.interactive-resources.co.uk

Mystery Money Grid (Euro)

Can you work out what the missing coins are?

	€ 0.92	€ 1.82	€ 1.22	€ 1.41	€ 2.27	€ 1.37
€ 0.68	20 EURO CENT	5 EURO CENT	20 EURO CENT	20 EURO CENT	2 EURO CENT	1 EURO CENT
€ 2.15	10 EURO CENT	2 EURO CENT	2 EURO CENT	1 EURO	1 EURO	1 EURO CENT
€ 1.65	50 EURO CENT	5 EURO CENT	50 EURO CENT	5 EURO CENT	50 EURO CENT	5 EURO CENT
€ 1.70	5 EURO CENT	20 EURO CENT	20 EURO CENT	5 EURO CENT	20 EURO CENT	1 EURO
€ 0.97	2 EURO CENT	50 EURO CENT	10 EURO CENT	10 EURO CENT	5 EURO CENT	20 EURO CENT
€ 1.86	5 EURO CENT	1 EURO	20 EURO CENT	1 EURO CENT	50 EURO CENT	10 EURO CENT

interactiveResources
www.interactive-resources.co.uk