Mystery Money Grid (Euro)

Can you work out what the missing coins are?

	€ 2.37	€ 1.74	€ 0.56	€ 0.70	€ 1.77	€ 2.24
€ 2.23		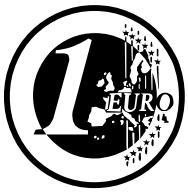	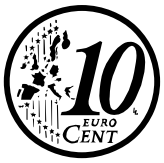		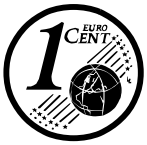	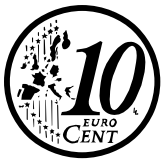
€ 1.27	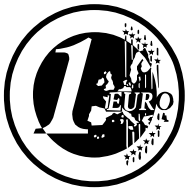		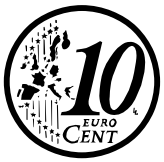	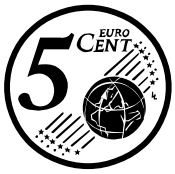	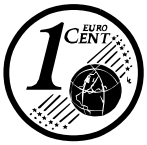	
€ 1.86		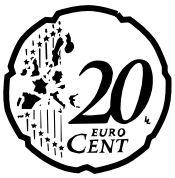	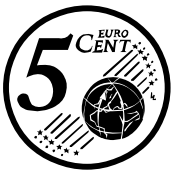	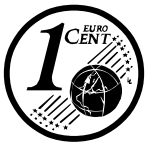		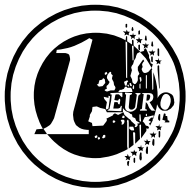
€ 1.35		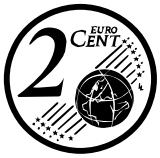	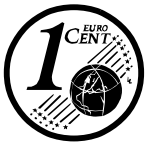	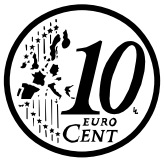	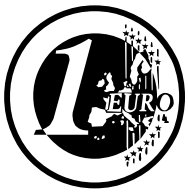	
€ 1.78	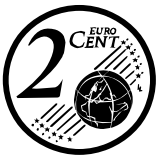	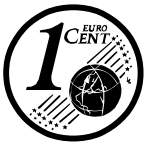	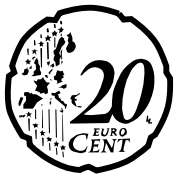	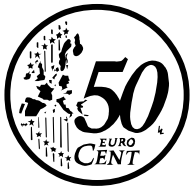		
€ 0.89	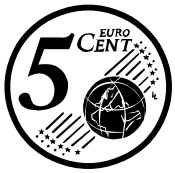			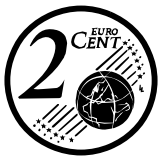	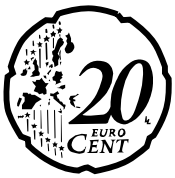	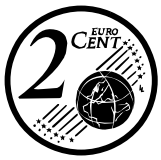

interactiveResources
www.interactive-resources.co.uk

Mystery Money Grid (Euro)

Can you work out what the missing coins are?

	€ 2.37	€ 1.74	€ 0.56	€ 0.70	€ 1.77	€ 2.24
€ 2.23	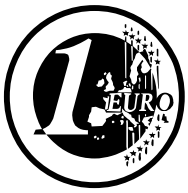	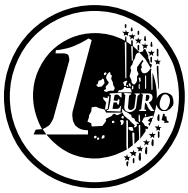	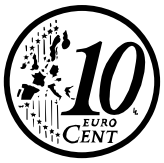	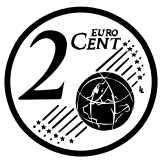	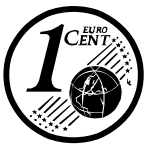	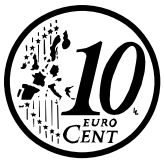
€ 1.27	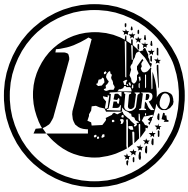	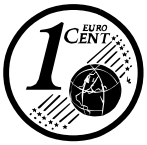	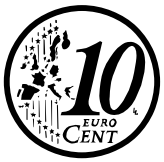	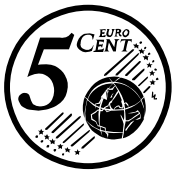	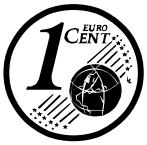	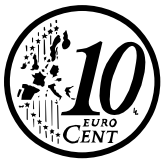
€ 1.86	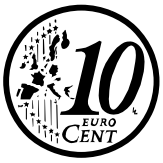	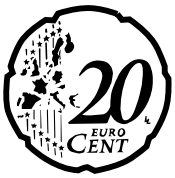	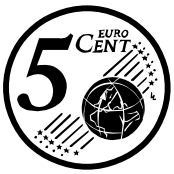	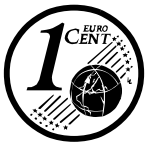	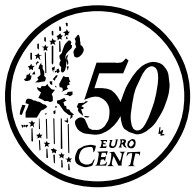	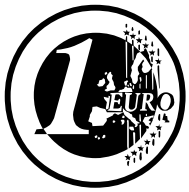
€ 1.35	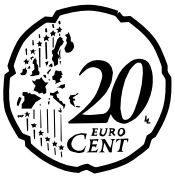	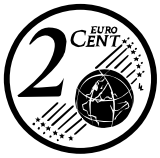	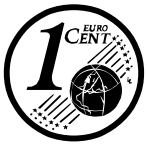	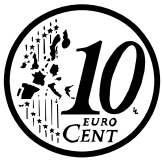	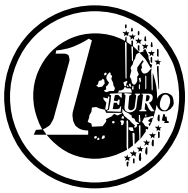	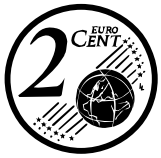
€ 1.78	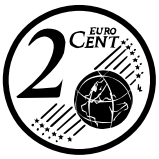	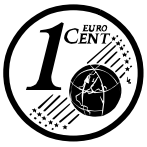	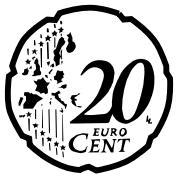	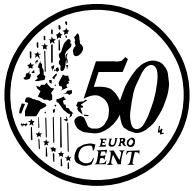	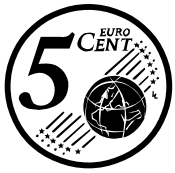	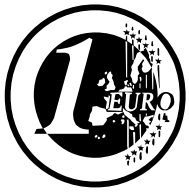
€ 0.89	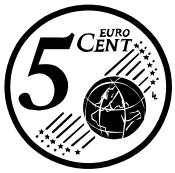	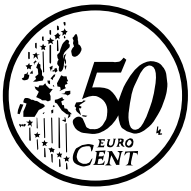	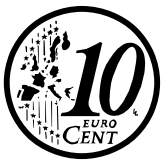	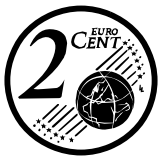	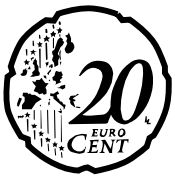	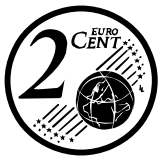

interactiveResources
www.interactive-resources.co.uk