Mystery Money Grid (Euro)

Can you work out what the missing coins are?

	€ 1.53	€ 2.37	€ 3.31	€ 1.32	€ 0.90	€ 1.72
€ 1.92		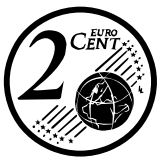	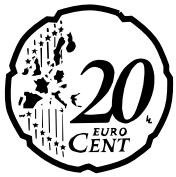		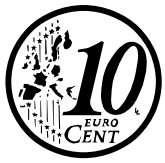	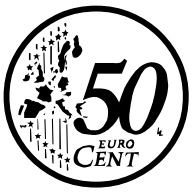
€ 1.36			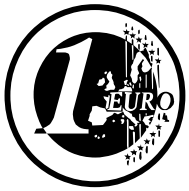	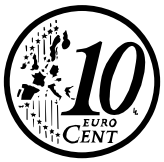	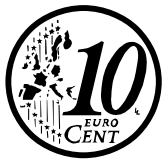	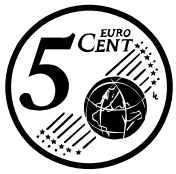
€ 2.02		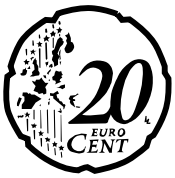	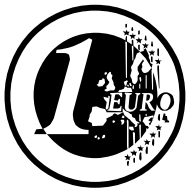		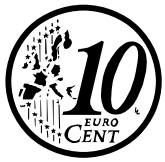	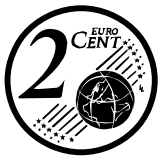
€ 2.32	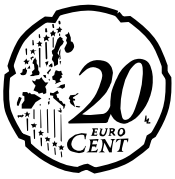	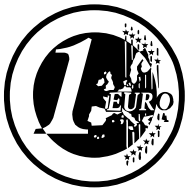	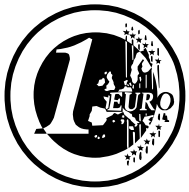	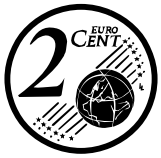		
€ 2.13		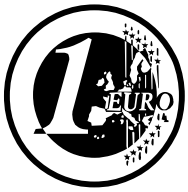		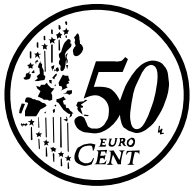	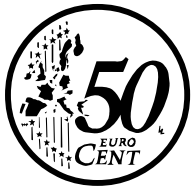	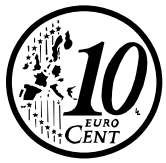
€ 1.40		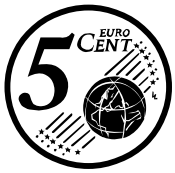	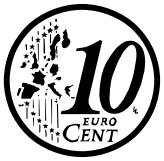		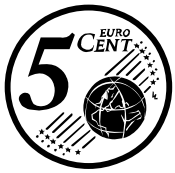	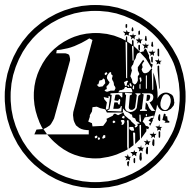

interactiveResources
www.interactive-resources.co.uk

Mystery Money Grid (Euro)

Can you work out what the missing coins are?

	€ 1.53	€ 2.37	€ 3.31	€ 1.32	€ 0.90	€ 1.72
€ 1.92	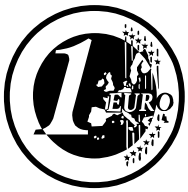	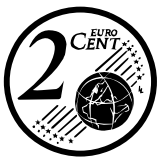	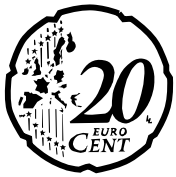	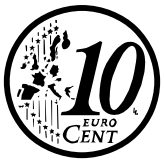	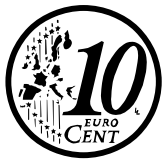	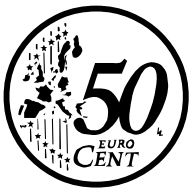
€ 1.36	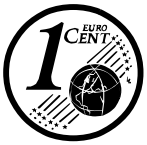	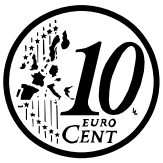	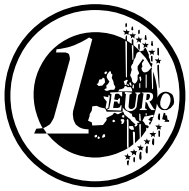	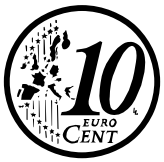	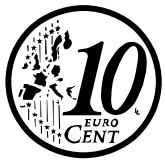	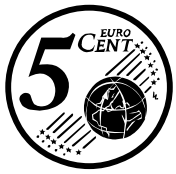
€ 2.02	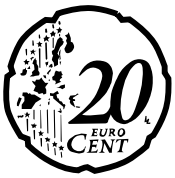	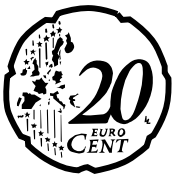	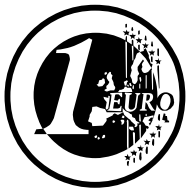	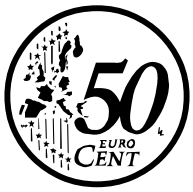	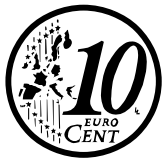	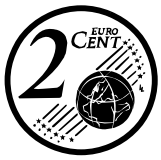
€ 2.32	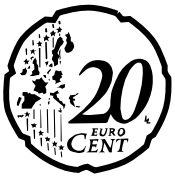	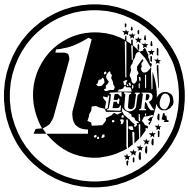	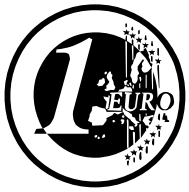	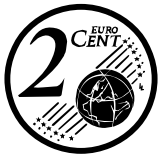	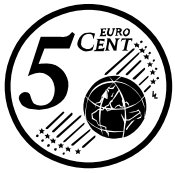	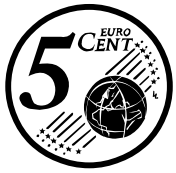
€ 2.13	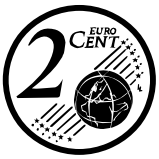	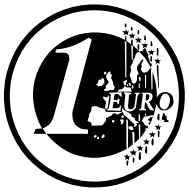	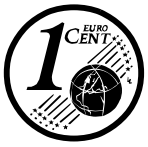	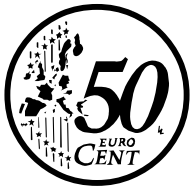	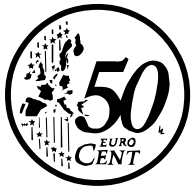	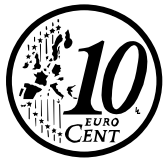
€ 1.40	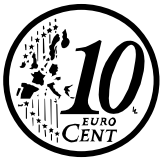	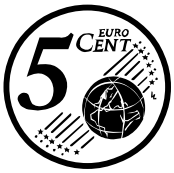	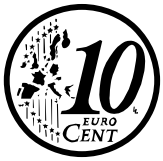	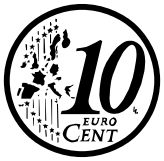	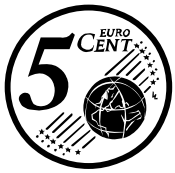	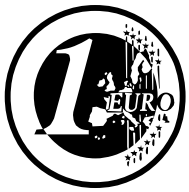

interactiveResources
www.interactive-resources.co.uk