Mystery Money Grid (Euro)

Can you work out what the missing coins are?

	€ 0.38	€ 0.37	€ 0.33	€ 0.29	€ 0.22	€ 0.25
€ 0.29	1 EURO CENT	10 EURO CENT		2 EURO CENT		10 EURO CENT
€ 0.28		5 EURO CENT	5 EURO CENT	5 EURO CENT		1 EURO CENT
€ 0.28	2 EURO CENT	10 EURO CENT	2 EURO CENT		2 EURO CENT	
€ 0.29			5 EURO CENT	5 EURO CENT	2 EURO CENT	10 EURO CENT
€ 0.32			10 EURO CENT	5 EURO CENT	1 EURO CENT	1 EURO CENT
€ 0.38	10 EURO CENT	5 EURO CENT			10 EURO CENT	1 EURO CENT

interactiveResources
www.interactive-resources.co.uk

Mystery Money Grid (Euro)

Can you work out what the missing coins are?

	€ 0.38	€ 0.37	€ 0.33	€ 0.29	€ 0.22	€ 0.25
€ 0.29	1	10	1	2	5	10
€ 0.28	10	5	5	5	2	1
€ 0.28	2	10	2	10	2	2
€ 0.29	5	2	5	5	2	10
€ 0.32	10	5	10	5	1	1
€ 0.38	10	5	10	2	10	1

interactiveResources
www.interactive-resources.co.uk