Mystery Money Grid (Euro)

Can you work out what the missing coins are?

	€ 0.63	€ 0.40	€ 0.65	€ 0.52	€ 0.19	€ 0.59
€ 0.36		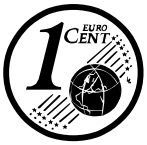	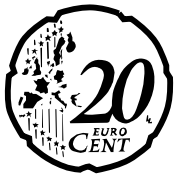	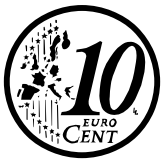	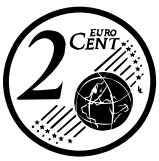	
€ 0.46	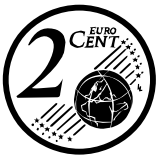	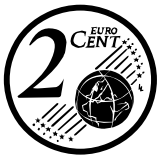			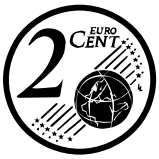	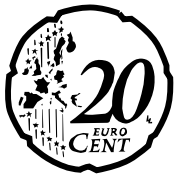
€ 0.42	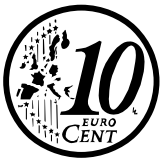	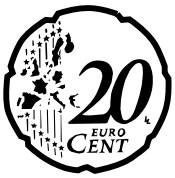			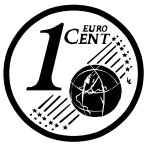	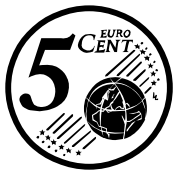
€ 0.57		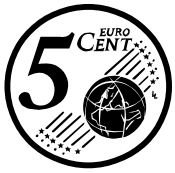		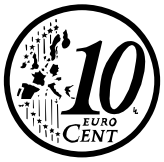	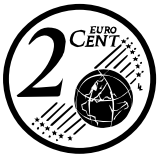	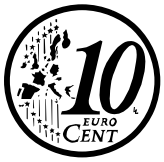
€ 0.63			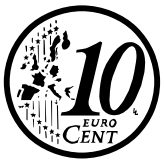	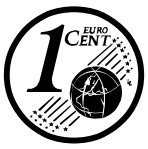	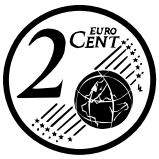	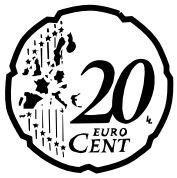
€ 0.54	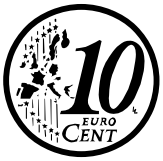	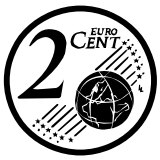	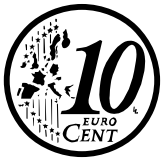	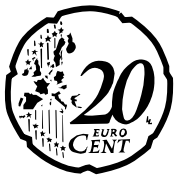		

interactiveResources
www.interactive-resources.co.uk

Mystery Money Grid (Euro)

Can you work out what the missing coins are?

	€ 0.63	€ 0.40	€ 0.65	€ 0.52	€ 0.19	€ 0.59
€ 0.36	1 EURO CENT	1 EURO CENT	20 EURO CENT	10 EURO CENT	2 EURO CENT	2 EURO CENT
€ 0.46	2 EURO CENT	2 EURO CENT	10 EURO CENT	10 EURO CENT	2 EURO CENT	20 EURO CENT
€ 0.42	10 EURO CENT	20 EURO CENT	5 EURO CENT	1 EURO CENT	1 EURO CENT	5 EURO CENT
€ 0.57	20 EURO CENT	5 EURO CENT	10 EURO CENT	10 EURO CENT	2 EURO CENT	10 EURO CENT
€ 0.63	20 EURO CENT	10 EURO CENT	10 EURO CENT	1 EURO CENT	2 EURO CENT	20 EURO CENT
€ 0.54	10 EURO CENT	2 EURO CENT	10 EURO CENT	20 EURO CENT	10 EURO CENT	2 EURO CENT

interactiveResources
www.interactive-resources.co.uk