Mystery Money Grid (Euro)

Can you work out what the missing coins are?

	€ 0.48	€ 0.36	€ 0.45	€ 0.58	€ 0.48	€ 0.71
€ 0.49	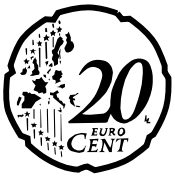		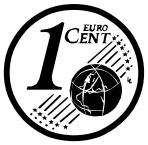	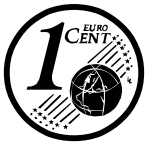	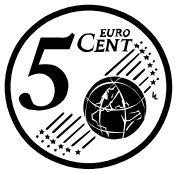	
€ 0.67		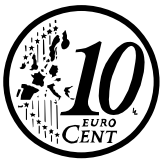		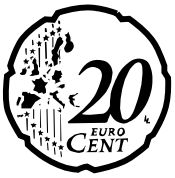	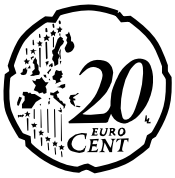	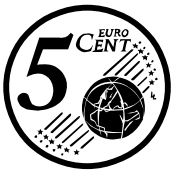
€ 0.39	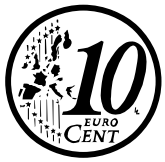	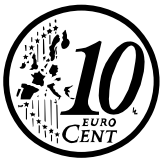	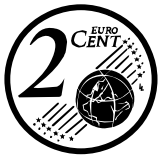			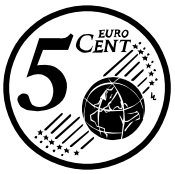
€ 0.45		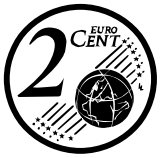		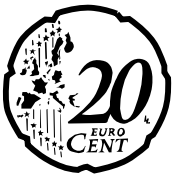	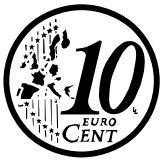	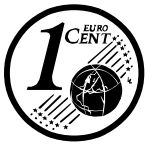
€ 0.70	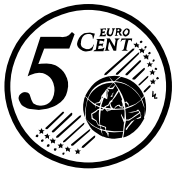	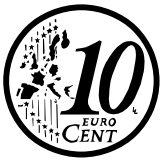	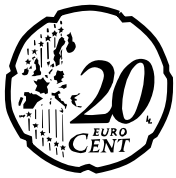	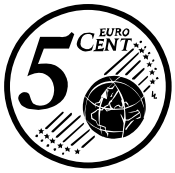		
€ 0.36	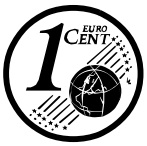	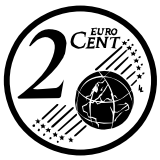		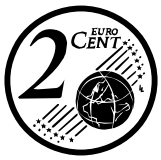		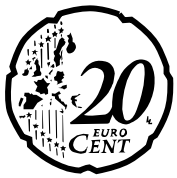

interactiveResources
www.interactive-resources.co.uk

Mystery Money Grid (Euro)

Can you work out what the missing coins are?

	€ 0.48	€ 0.36	€ 0.45	€ 0.58	€ 0.48	€ 0.71
€ 0.49	20 EURO CENT	2 EURO CENT	1 EURO CENT	1 EURO CENT	5 EURO CENT	20 EURO CENT
€ 0.67	2 EURO CENT	10 EURO CENT	10 EURO CENT	20 EURO CENT	20 EURO CENT	5 EURO CENT
€ 0.39	10 EURO CENT	10 EURO CENT	2 EURO CENT	10 EURO CENT	2 EURO CENT	5 EURO CENT
€ 0.45	10 EURO CENT	2 EURO CENT	2 EURO CENT	20 EURO CENT	10 EURO CENT	1 EURO CENT
€ 0.70	5 EURO CENT	10 EURO CENT	20 EURO CENT	5 EURO CENT	10 EURO CENT	20 EURO CENT
€ 0.36	1 EURO CENT	2 EURO CENT	10 EURO CENT	2 EURO CENT	1 EURO CENT	20 EURO CENT

interactiveResources
www.interactive-resources.co.uk