Mystery Money Grid (Euro)

Can you work out what the missing coins are?

	€ 1.66	€ 0.31	€ 0.66	€ 0.67	€ 1.11	€ 1.13
€ 0.47	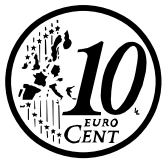		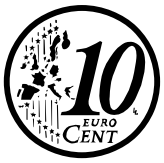		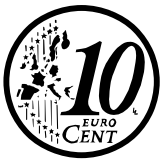	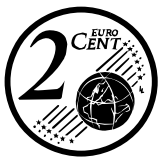
€ 0.68	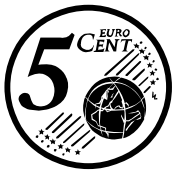	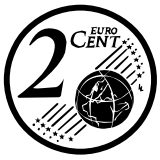	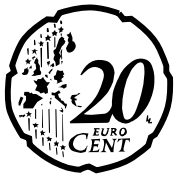		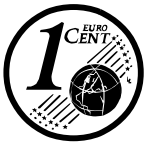	
€ 1.15	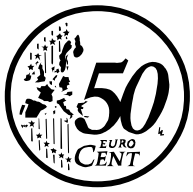		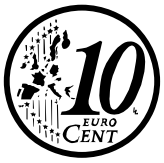	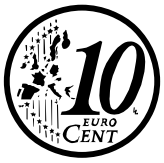	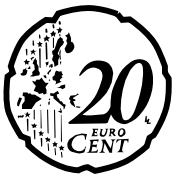	
€ 0.94	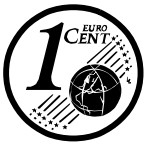		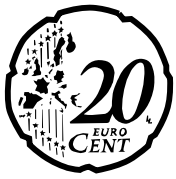	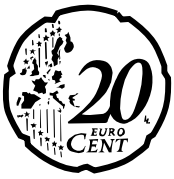	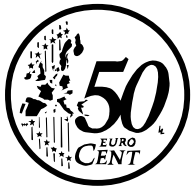	
€ 1.27		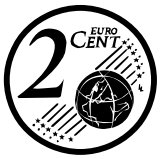	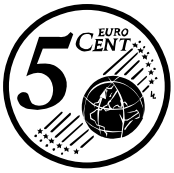	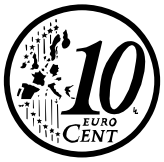		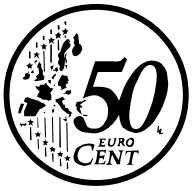
€ 1.03	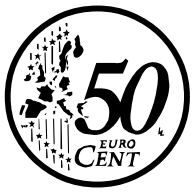		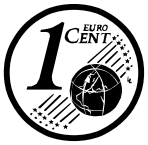	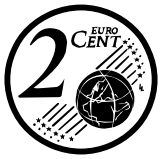	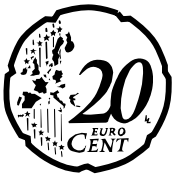	

interactiveResources
www.interactive-resources.co.uk

Mystery Money Grid (Euro)

Can you work out what the missing coins are?

	€ 1.66	€ 0.31	€ 0.66	€ 0.67	€ 1.11	€ 1.13
€ 0.47	10 EURO CENT	10 EURO CENT	10 EURO CENT	5 EURO CENT	10 EURO CENT	2 EURO CENT
€ 0.68	5 EURO CENT	2 EURO CENT	20 EURO CENT	20 EURO CENT	1 EURO CENT	20 EURO CENT
€ 1.15	50 EURO CENT	5 EURO CENT	10 EURO CENT	10 EURO CENT	20 EURO CENT	20 EURO CENT
€ 0.94	1 EURO CENT	2 EURO CENT	20 EURO CENT	20 EURO CENT	50 EURO CENT	1 EURO CENT
€ 1.27	50 EURO CENT	2 EURO CENT	5 EURO CENT	10 EURO CENT	10 EURO CENT	50 EURO CENT
€ 1.03	50 EURO CENT	10 EURO CENT	1 EURO CENT	2 EURO CENT	20 EURO CENT	20 EURO CENT

interactiveResources
www.interactive-resources.co.uk