Mystery Money Grid (Euro)

Can you work out what the missing coins are?

	€ 1.09	€ 1.27	€ 1.04	€ 1.45	€ 0.53	€ 0.83
€ 1.72	1		20		1	50
€ 0.94	50		2	20	20	
€ 0.24	1			10	5	5
€ 1.32	50			5	5	2
€ 1.37	2	50	10	50		
€ 0.62			20	10	2	20

interactiveResources
www.interactive-resources.co.uk

Mystery Money Grid (Euro)

Can you work out what the missing coins are?

	€ 1.09	€ 1.27	€ 1.04	€ 1.45	€ 0.53	€ 0.83
€ 1.72	1	50	20	50	1	50
€ 0.94	50	1	2	20	20	1
€ 0.24	1	1	2	10	5	5
€ 1.32	50	20	50	5	5	2
€ 1.37	2	50	10	50	20	5
€ 0.62	5	5	20	10	2	20

interactiveResources
www.interactive-resources.co.uk