Mystery Money Grid (Euro)

Can you work out what the missing coins are?

	€ 1.04	€ 1.82	€ 1.22	€ 0.88	€ 0.82	€ 1.37
€ 1.95			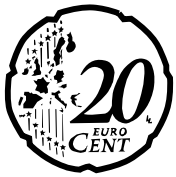	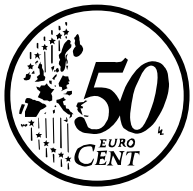	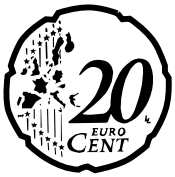	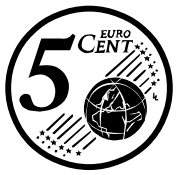
€ 1.25	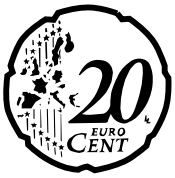	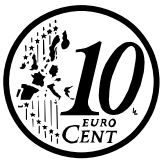			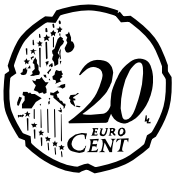	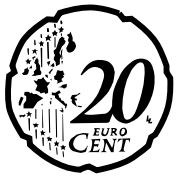
€ 0.56	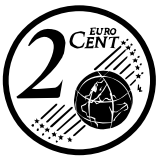	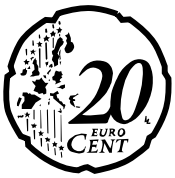		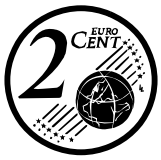	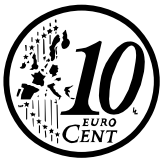	
€ 0.84	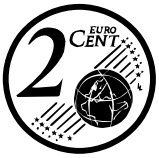			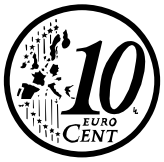	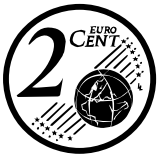	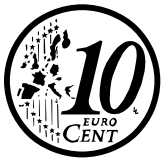
€ 0.85	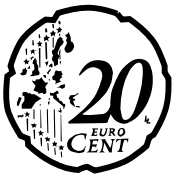	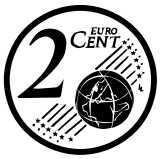			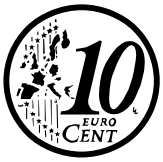	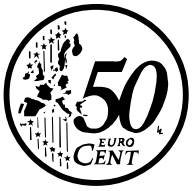
€ 1.70	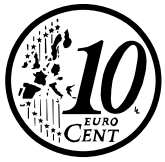	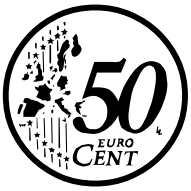		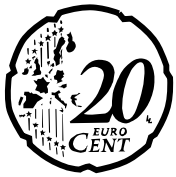		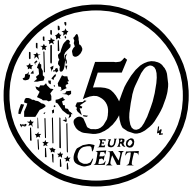

interactiveResources
www.interactive-resources.co.uk

Mystery Money Grid (Euro)

Can you work out what the missing coins are?

	€ 1.04	€ 1.82	€ 1.22	€ 0.88	€ 0.82	€ 1.37
€ 1.95	50	50	20	50	20	5
€ 1.25	20	10	50	5	20	20
€ 0.56	2	20	20	2	10	2
€ 0.84	2	50	10	10	2	10
€ 0.85	20	2	2	1	10	50
€ 1.70	10	50	20	20	20	50

interactiveResources
www.interactive-resources.co.uk