Mystery Money Grid

Can you work out what the missing coins are?

	£0.25	£0.74	£0.40	£0.16	£0.15	£0.41
£0.30		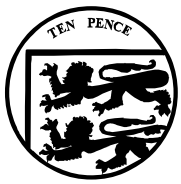		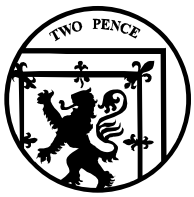	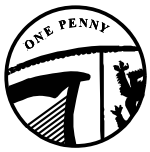	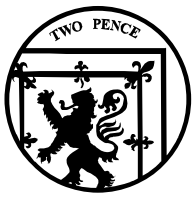
£0.26	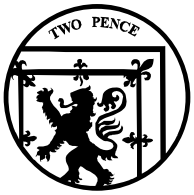	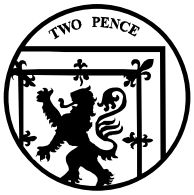	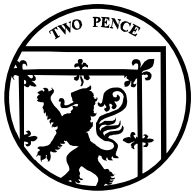		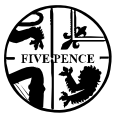	
£0.12	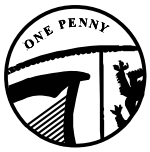	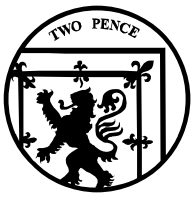	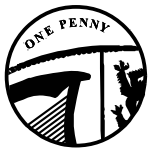		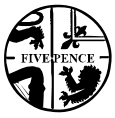	
£0.53	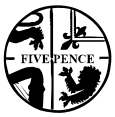	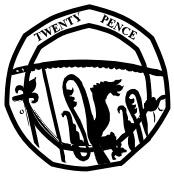		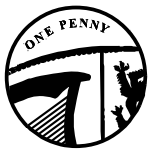	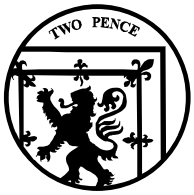	
£0.40	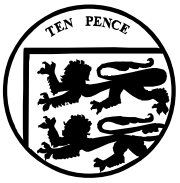	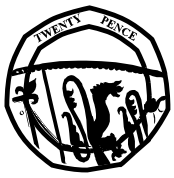			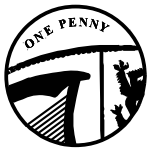	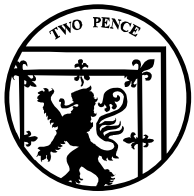
£0.50	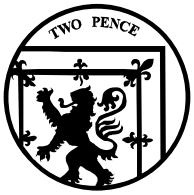		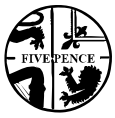	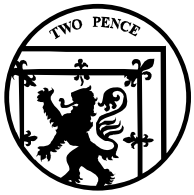	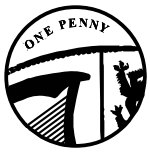	

interactiveResources
www.interactive-resources.co.uk