Mystery Money Grid

Can you work out what the missing coins are?

	£0.49	£0.50	£0.27	£0.54	£0.42	£0.50
£0.36	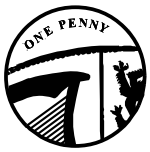	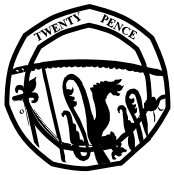	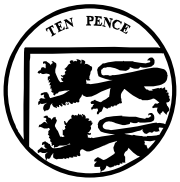		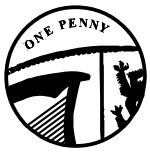	
£0.54	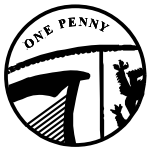	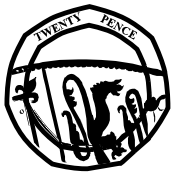		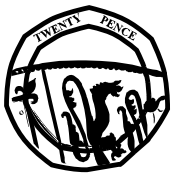		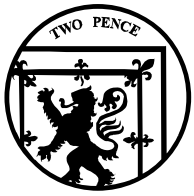
£0.53	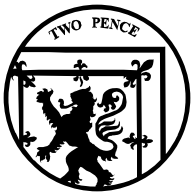	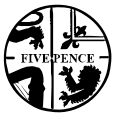	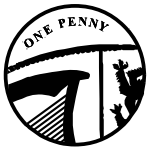	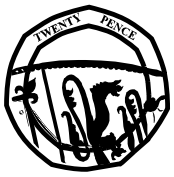		
£0.59	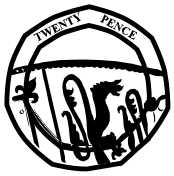	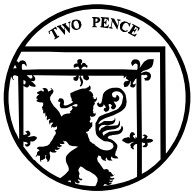	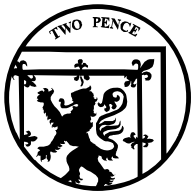			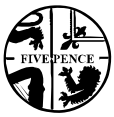
£0.40	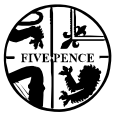	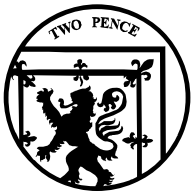	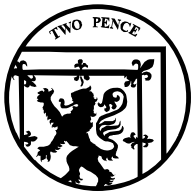	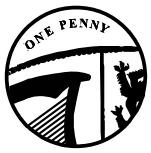		
£0.30		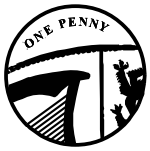	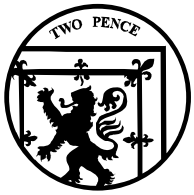		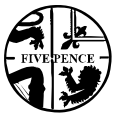	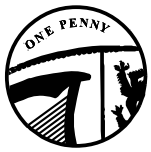

interactiveResources
www.interactive-resources.co.uk