# Mystery Money Grid

## Can you work out what the missing coins are?

| | £0.32 | £0.65 | £0.56 | £0.57 | £0.34 | £0.65 |
|---|---|---|---|---|---|---|
| £0.26 | | 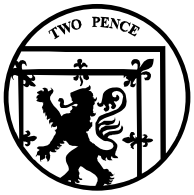  | 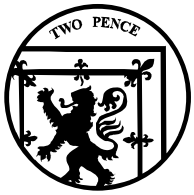  | 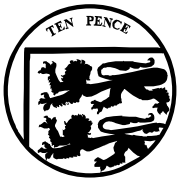  | 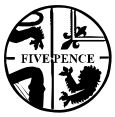  | |
| £0.92 | | 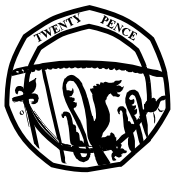  | 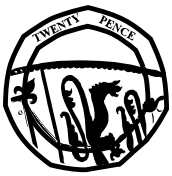  | | 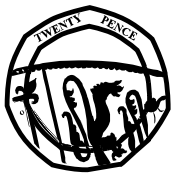  | 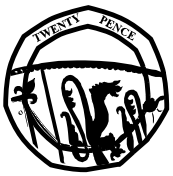  |
| £0.53 | | 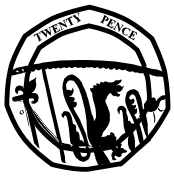  | 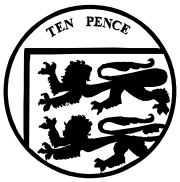  | 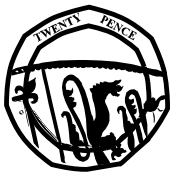  | 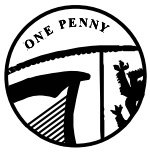  | |
| £0.62 | | 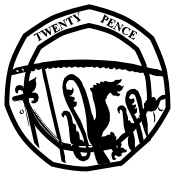  | 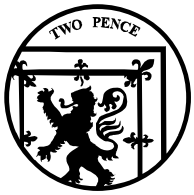  | | 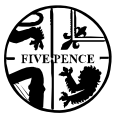  | 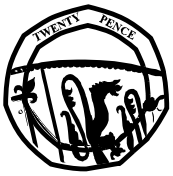  |
| £0.23 | | 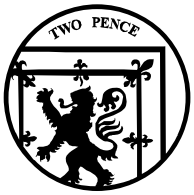  | 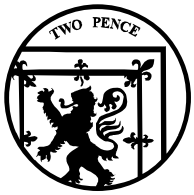  | 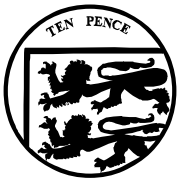  | 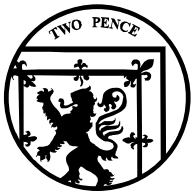  | |
| £0.53 | 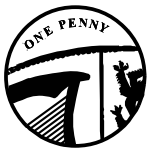  | 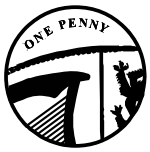  | | 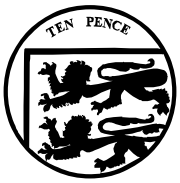  | | 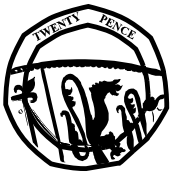  |

interactiveResources
www.interactive-resources.co.uk