Mystery Money Grid

Can you work out what the missing coins are?

	£0.16	£1.72	£0.93	£0.36	£1.57	£0.34
£0.66		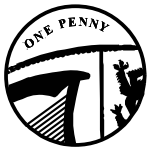	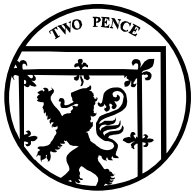	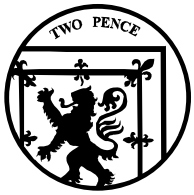	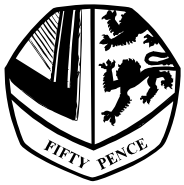	
£1.22	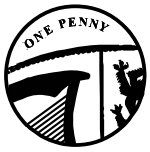		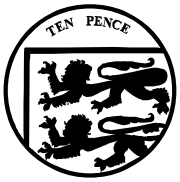		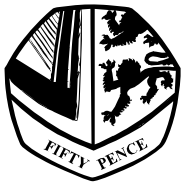	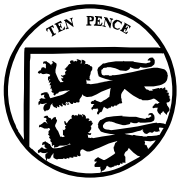
£0.64	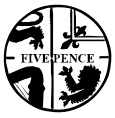		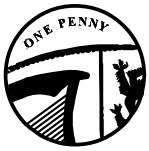		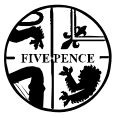	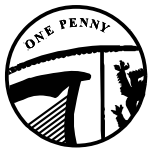
£0.56	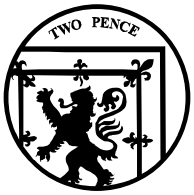		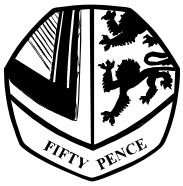	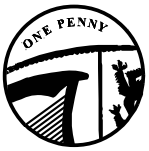	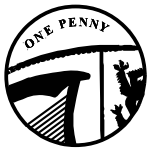	
£0.48	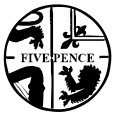	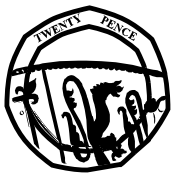			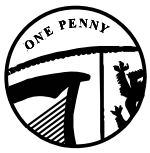	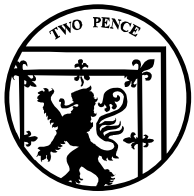
£1.52	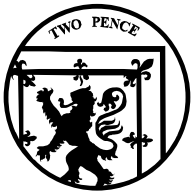		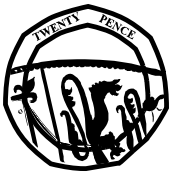	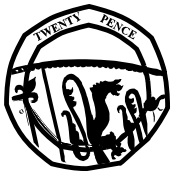	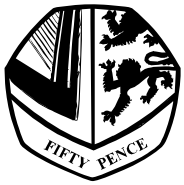	

interactiveResources
www.interactive-resources.co.uk