Mystery Money Grid

Can you work out what the missing coins are?

	£0.97	£0.58	£0.87	£0.78	£0.41	£1.46
£0.85		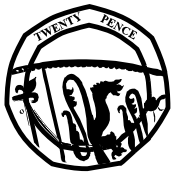	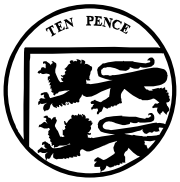		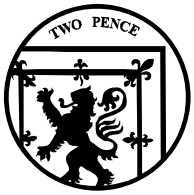	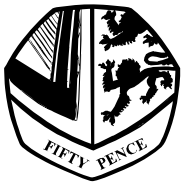
£1.07			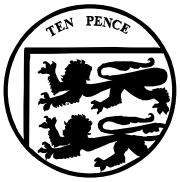	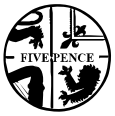	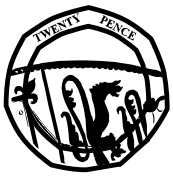	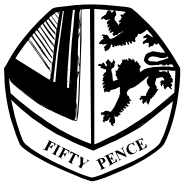
£0.46		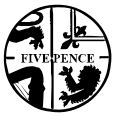	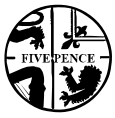	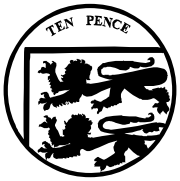		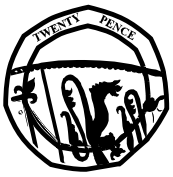
£1.45		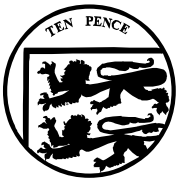		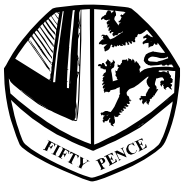	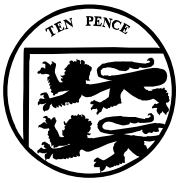	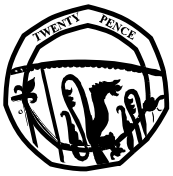
£0.36	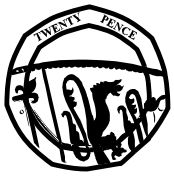	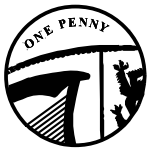		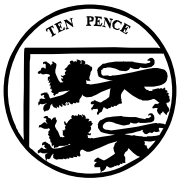		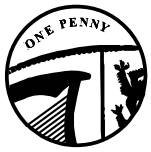
£0.88	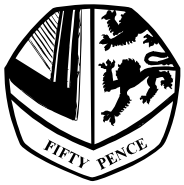	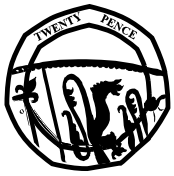			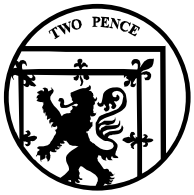	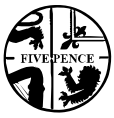

interactiveResources
www.interactive-resources.co.uk