Mystery Money Grid

Can you work out what the missing coins are?

	£1.28	£0.43	£0.87	£1.31	£1.09	£0.67
£1.32		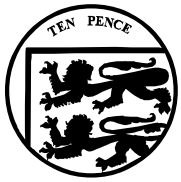	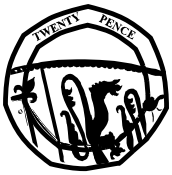	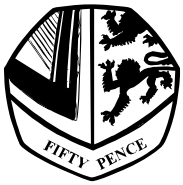	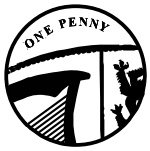	
£2.07	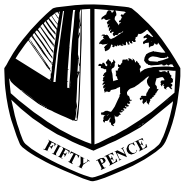	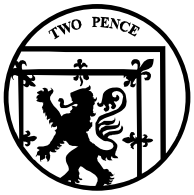		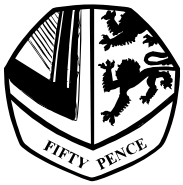	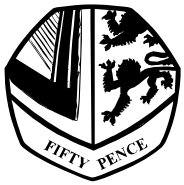	
£0.42	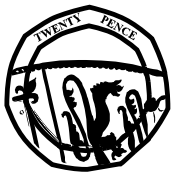	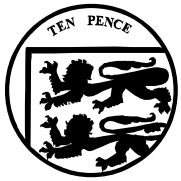		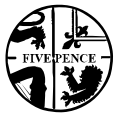		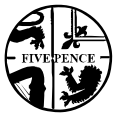
£0.24	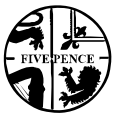	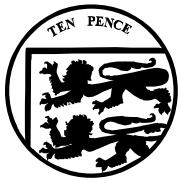			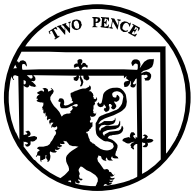	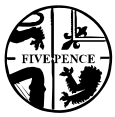
£1.37			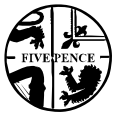	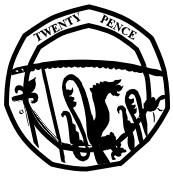	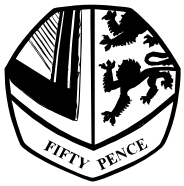	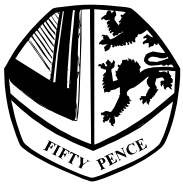
£0.23	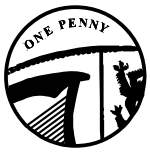	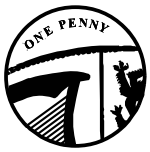	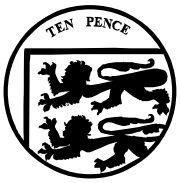			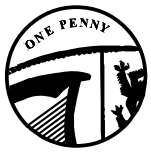

interactiveResources
www.interactive-resources.co.uk