Mystery Money Grid

Can you work out what the missing coins are?

	£1.78	£1.19	£1.27	£1.37	£1.73	£0.97
£1.66	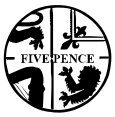	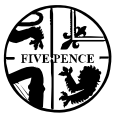			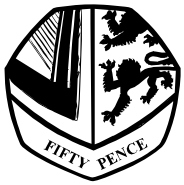	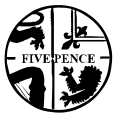
£0.62		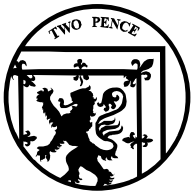	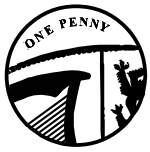	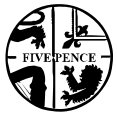		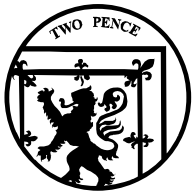
£2.10	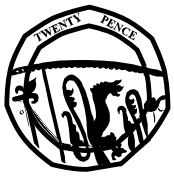			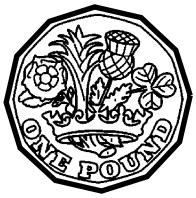	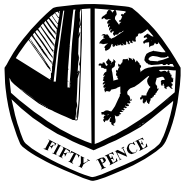	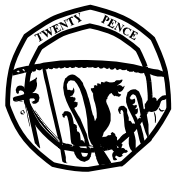
£1.19	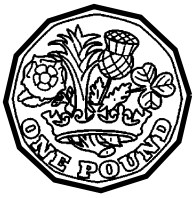	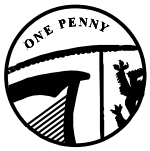		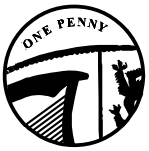	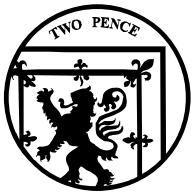	
£1.23	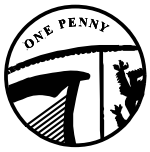		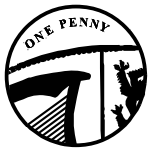	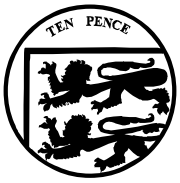	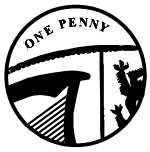	
£1.51	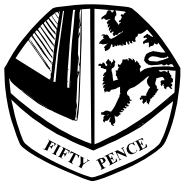	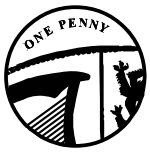		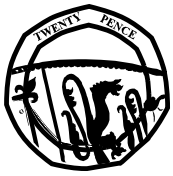		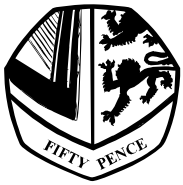

interactiveResources
www.interactive-resources.co.uk