Mystery Money Grid

Can you work out what the missing coins are?

	£1.61	£0.60	£1.07	£1.29	£2.27	£0.25
£2.26	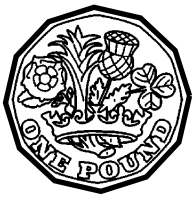		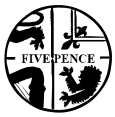	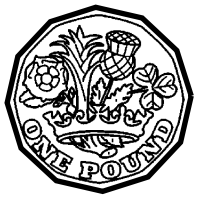		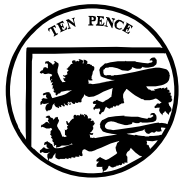
£0.28	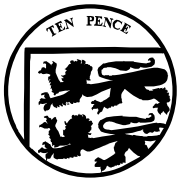		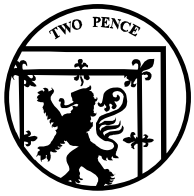		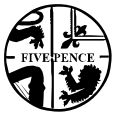	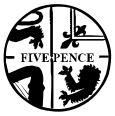
£1.13		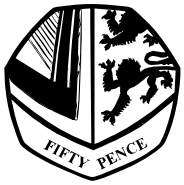		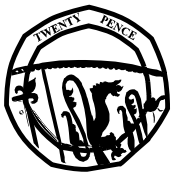	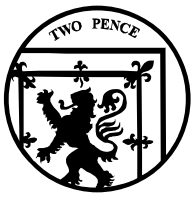	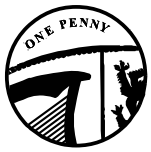
£1.37		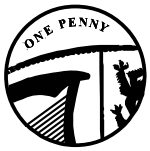	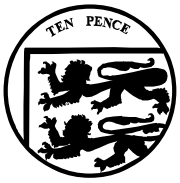	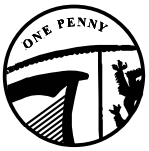	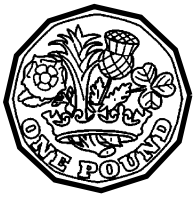	
£0.48	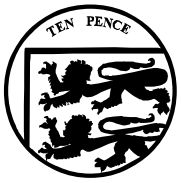		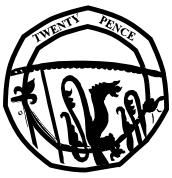	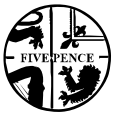	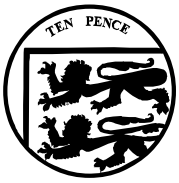	
£1.57	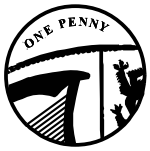	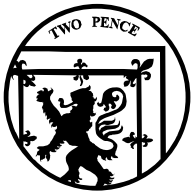	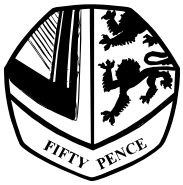	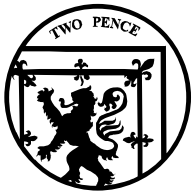		

interactiveResources
www.interactive-resources.co.uk