Mystery Money Grid

Can you work out what the missing coins are?

	£1.28	£1.44	£1.60	£2.22	£1.10	£1.55
£1.77		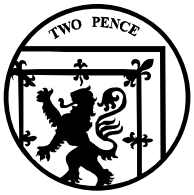	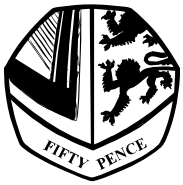	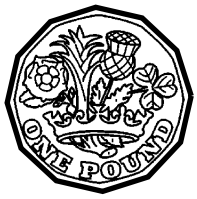	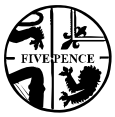	
£2.40	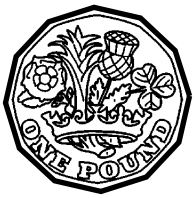	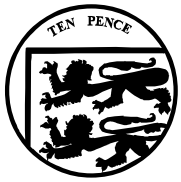	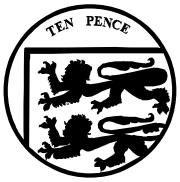		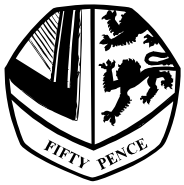	
£1.18	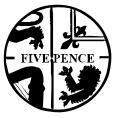	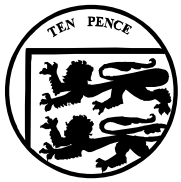	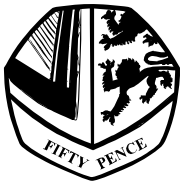	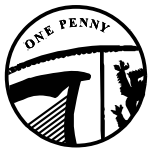		
£0.68		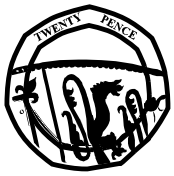	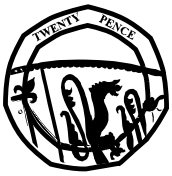		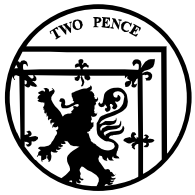	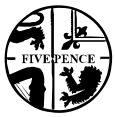
£0.54	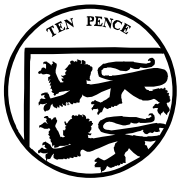	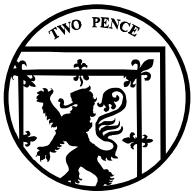		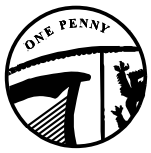	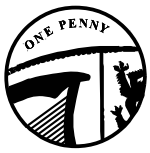	
£2.62		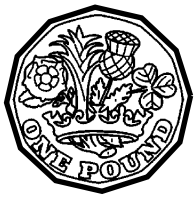		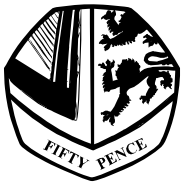	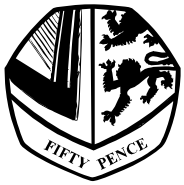	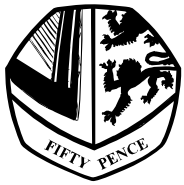

interactiveResources
www.interactive-resources.co.uk