Mystery Money Grid

Can you work out what the missing coins are?

	£4.61	£5.21	£5.15	£3.45	£1.59	£2.62
£6.20	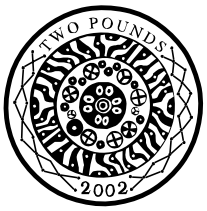		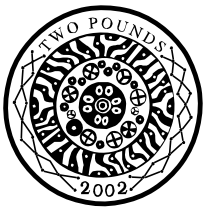	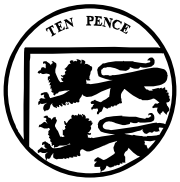		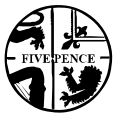
£0.68	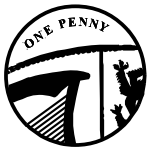		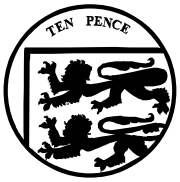	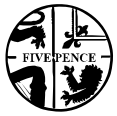		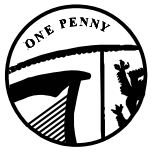
£4.55	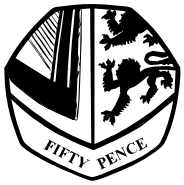	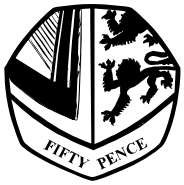			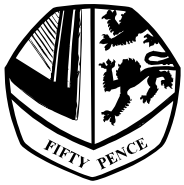	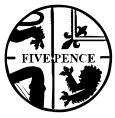
£3.28	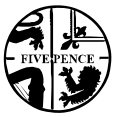			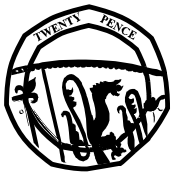	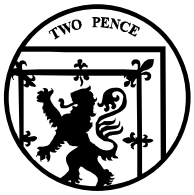	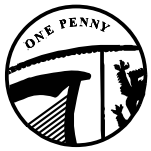
£3.21	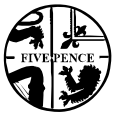	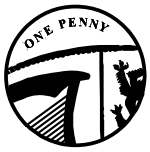			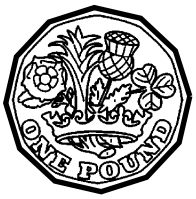	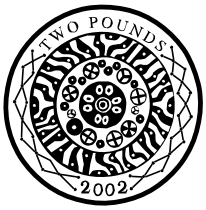
£4.71	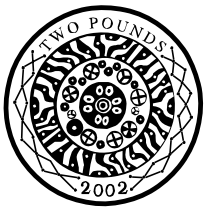			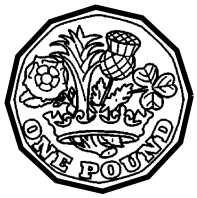	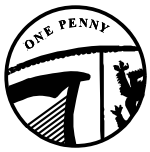	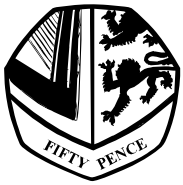

interactiveResources
www.interactive-resources.co.uk