Mystery Money Grid

Can you work out what the missing coins are?

	£5.20	£3.00	£4.10	£2.13	£2.17	£1.92
£2.73	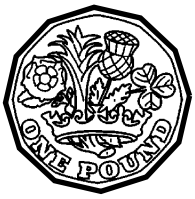	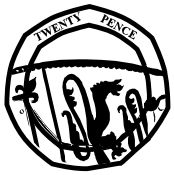	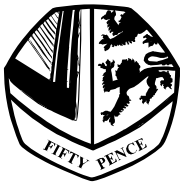		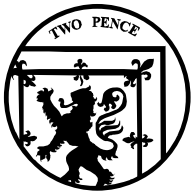	
£1.43		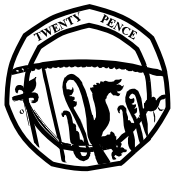	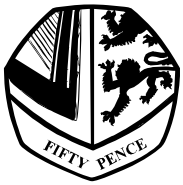	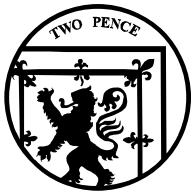	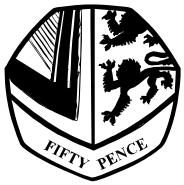	
£3.20	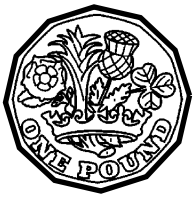			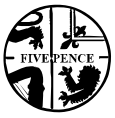	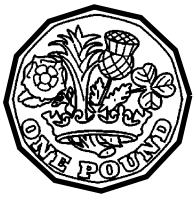	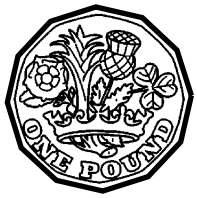
£1.76	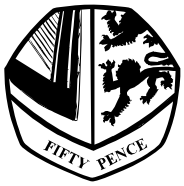		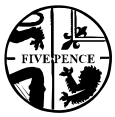		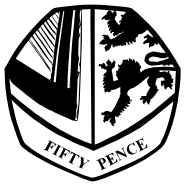	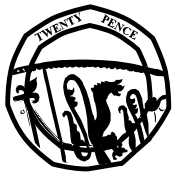
£4.05	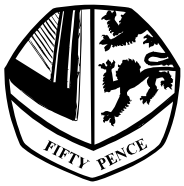		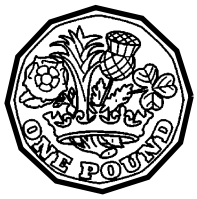	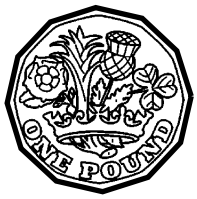		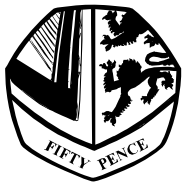
£5.35	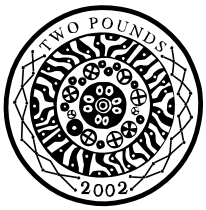		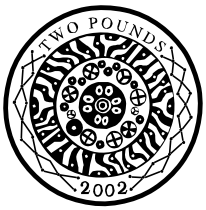	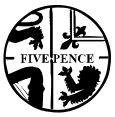		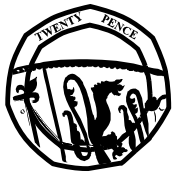

interactiveResources
www.interactive-resources.co.uk