# Mystery Money Grid

## Can you work out what the missing coins are?

| | £0.99 | £1.08 | £4.07 | £4.50 | £4.43 | £5.12 |
|---|---|---|---|---|---|---|
| £2.16 | 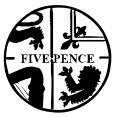 | 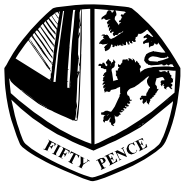 | | | 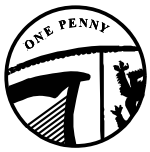 | 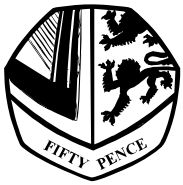 |
| £2.30 | 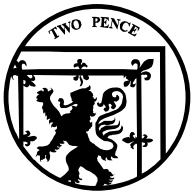 | | | 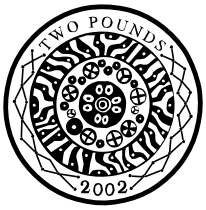 | 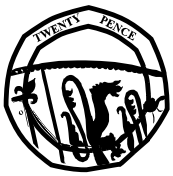 | 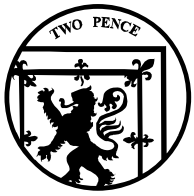 |
| £3.95 | 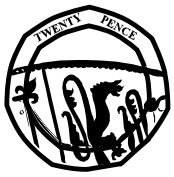 | | 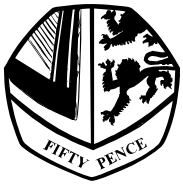 | 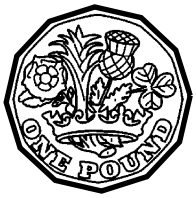 | 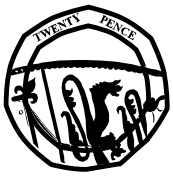 | |
| £1.52 | | | 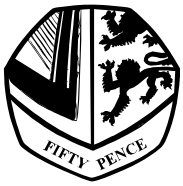 | 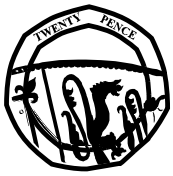 | 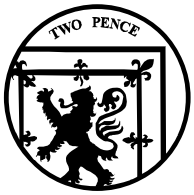 | 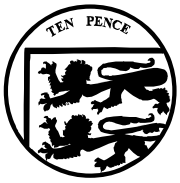 |
| £6.71 | | 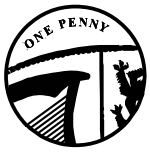 | 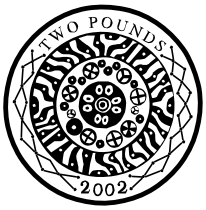 | 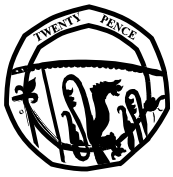 | | 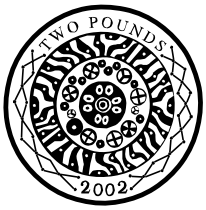 |
| £3.55 | | 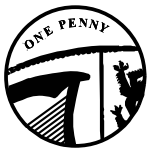 | 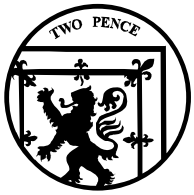 | 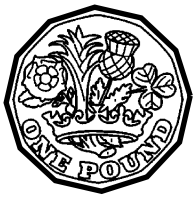 | 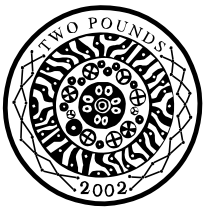 | |

interactiveResources
www.interactive-resources.co.uk