Mystery Money Grid

Can you work out what the missing coins are?

	£0.17	£0.16	£0.14	£0.20	£0.19	£0.18
£0.20		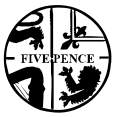	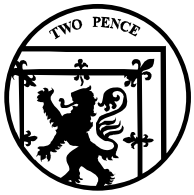	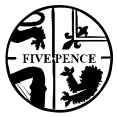	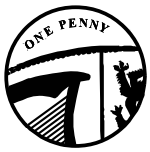	
£0.19	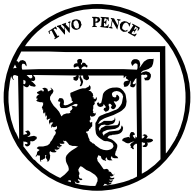	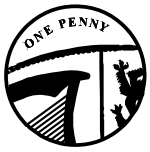		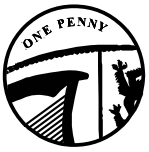	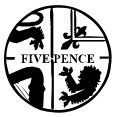	
£0.23			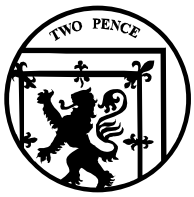	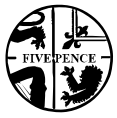	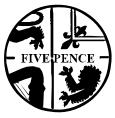	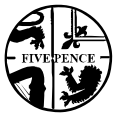
£0.10	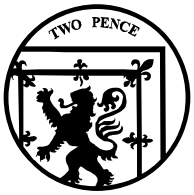		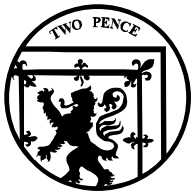	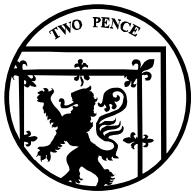		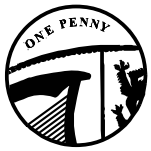
£0.17		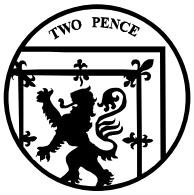	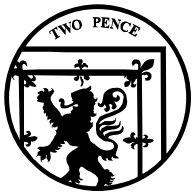		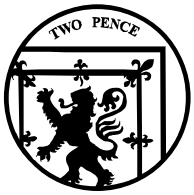	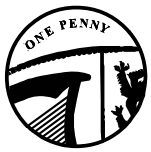
£0.15	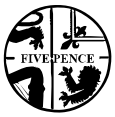	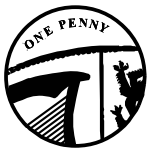			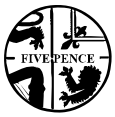	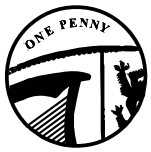

interactiveResources
www.interactive-resources.co.uk