Mystery Money Grid

Can you work out what the missing coins are?

	£0.17	£0.20	£0.07	£0.15	£0.16	£0.09
£0.10	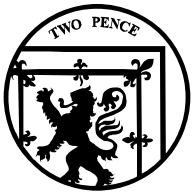	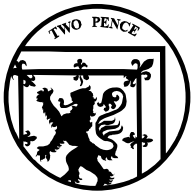			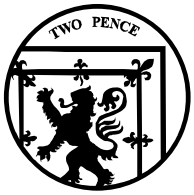	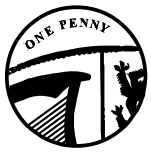
£0.15	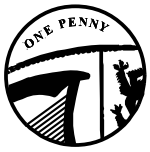	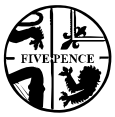	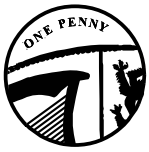			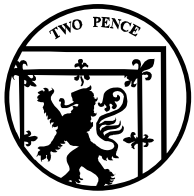
£0.12		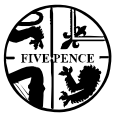	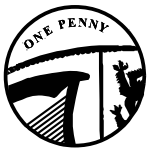	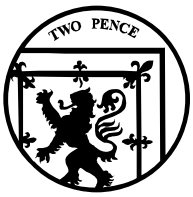	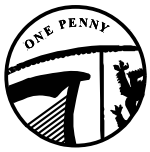	
£0.10		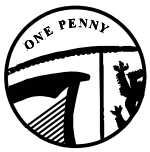	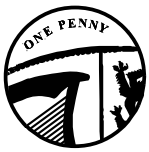		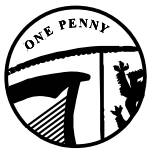	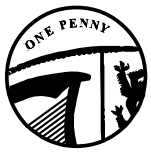
£0.23	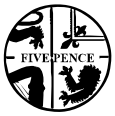			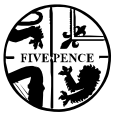	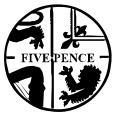	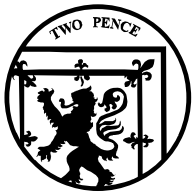
£0.14		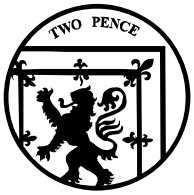		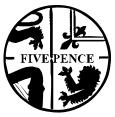	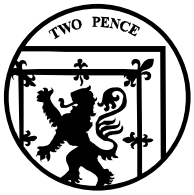	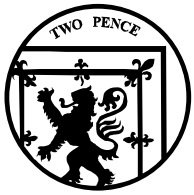

interactiveResources
www.interactive-resources.co.uk